Compare and classify triangles. Worksheet

Mathematics

Miss Parsons

Question 1

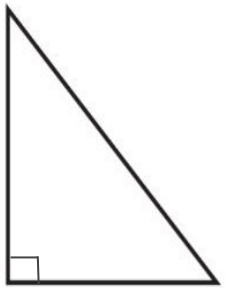

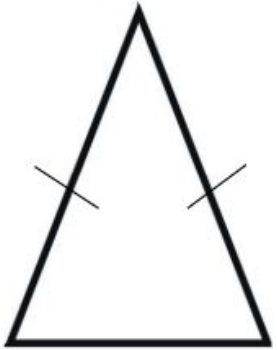

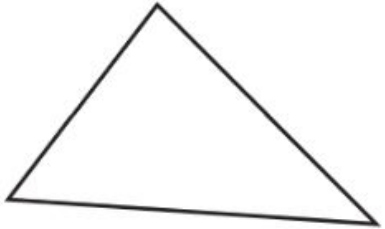

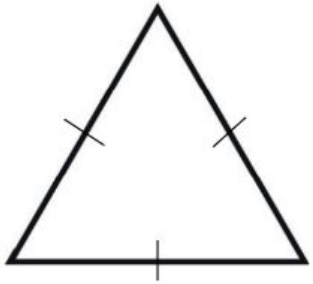

Match the triangle to the correct name. One of the triangles will point to two names.

Scalene **Equilateral** **Right angle** **Isosceles**

Question 2

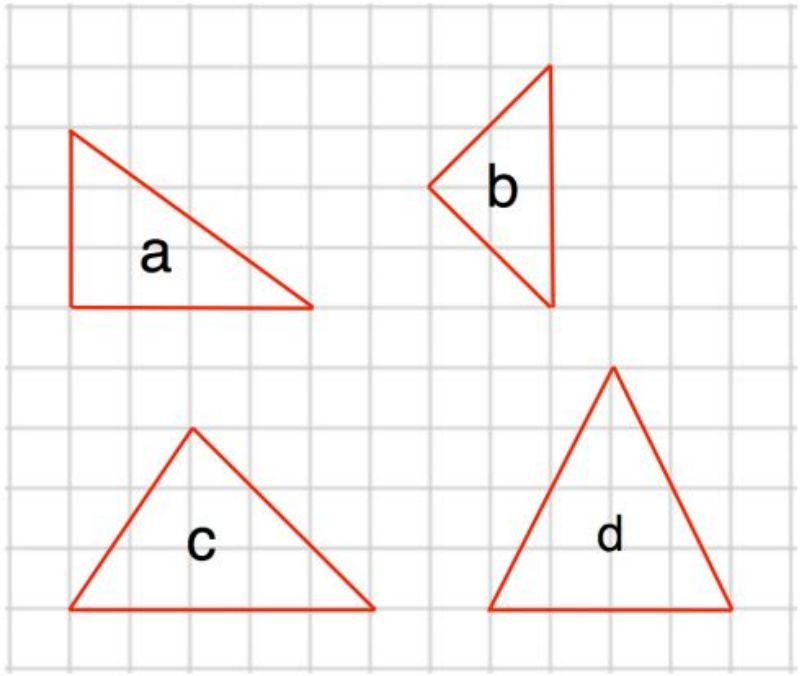

Write the letters of the two isosceles triangles.

Question 3

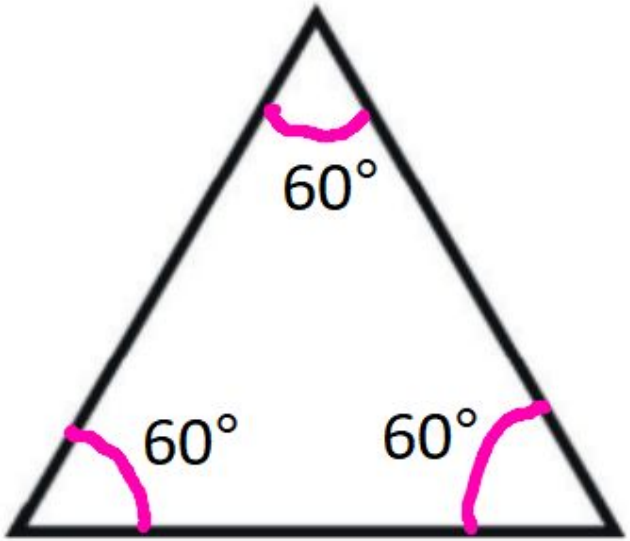

What type of triangle is shown?

Question 4

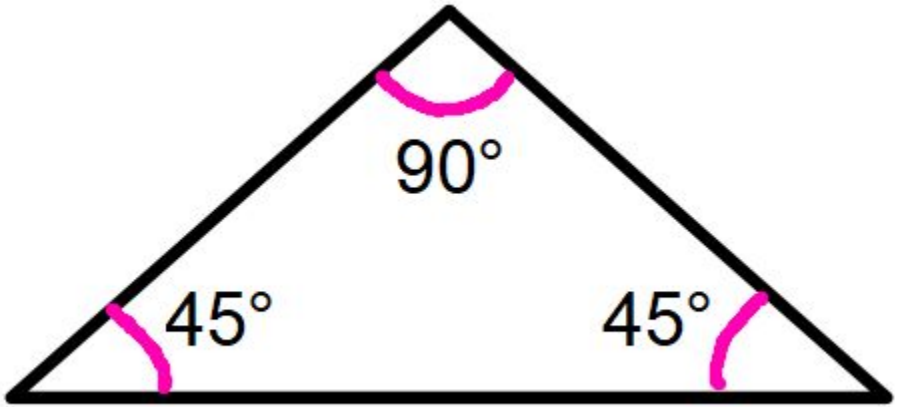

What type of triangle is shown?

Question 5

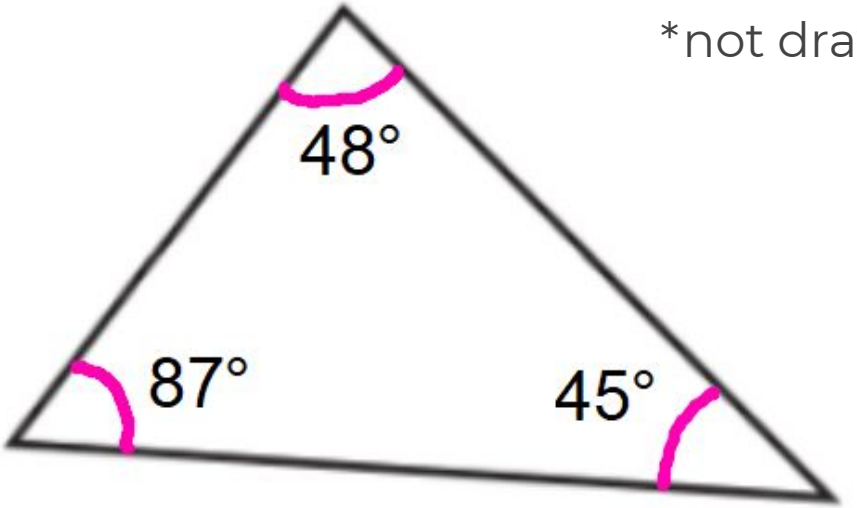

What type of triangle is shown?

*not drawn to scale

Question 6

Fatma says:

“I have drawn a triangle with one acute angle, one right angle and one obtuse angle.”

Explain why she is incorrect.