Mathematics

# Counting in twos, fives and tens

Mrs Bramble and Miss Sidhu

# Independent Task

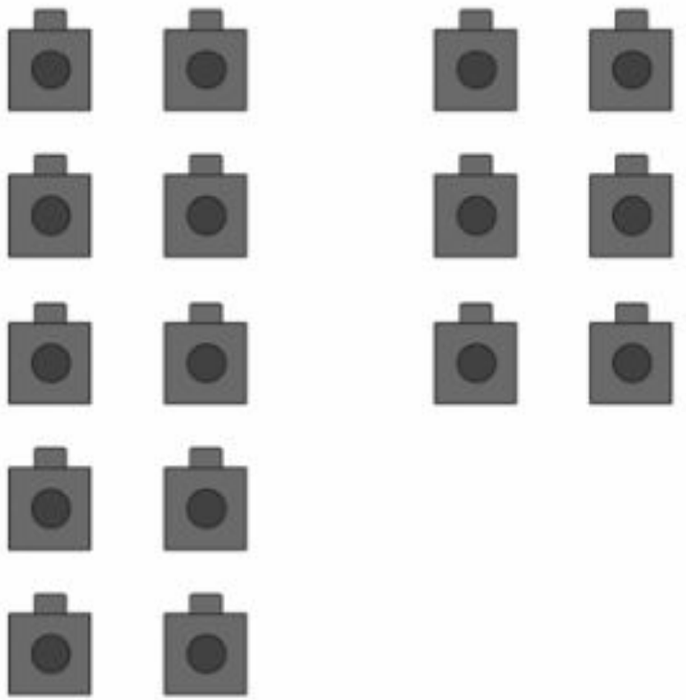

Total: ☐

**Count the cubes in either twos, fives and tens, then write the total in the box.**

# Independent Task

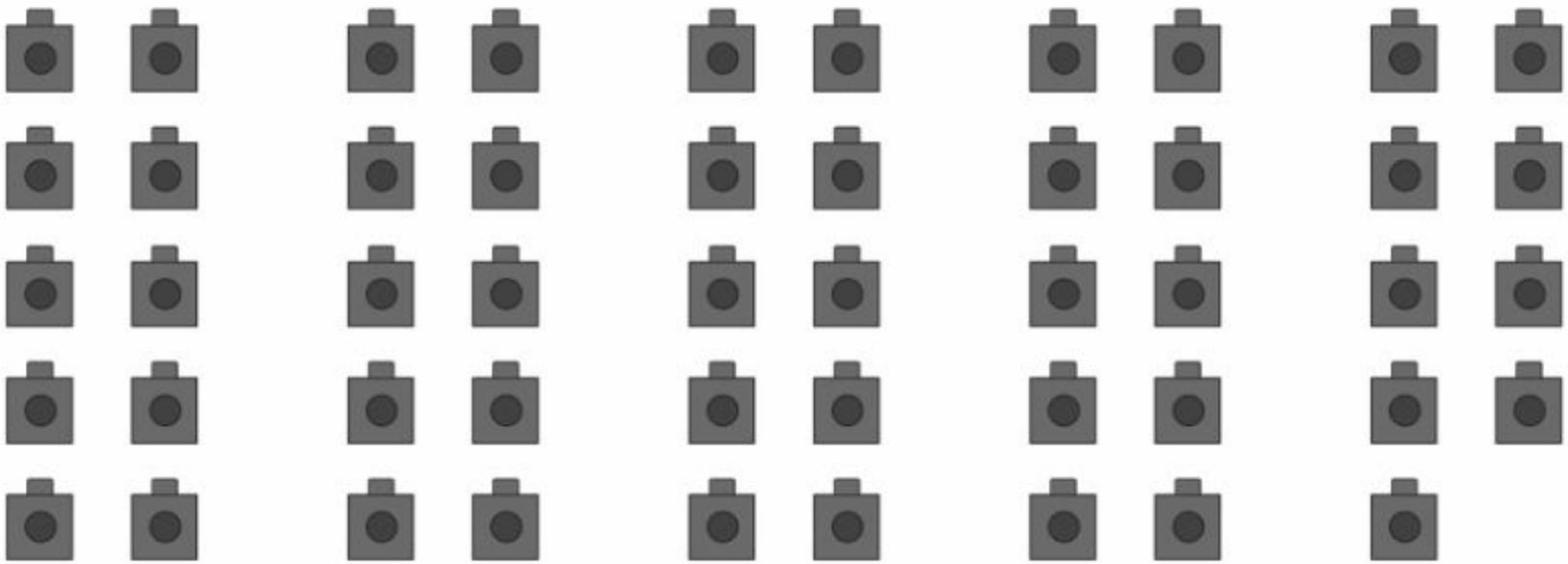

**Count the cubes in either twos, fives and tens, then write the total in the box.**

Total: ☐

# Support

| | | | | | | | | | |
|---|---|---|---|---|---|---|---|---|---|
| 1 | 2 | 3 | 4 | 5 | 6 | 7 | 8 | 9 | 10 |
| 11 | 12 | 13 | 14 | 15 | 16 | 17 | 18 | 19 | 20 |
| 21 | 22 | 23 | 24 | 25 | 26 | 27 | 28 | 29 | 30 |
| 31 | 32 | 33 | 34 | 35 | 36 | 37 | 38 | 39 | 40 |
| 41 | 42 | 43 | 44 | 45 | 46 | 47 | 48 | 49 | 50 |

# Answers

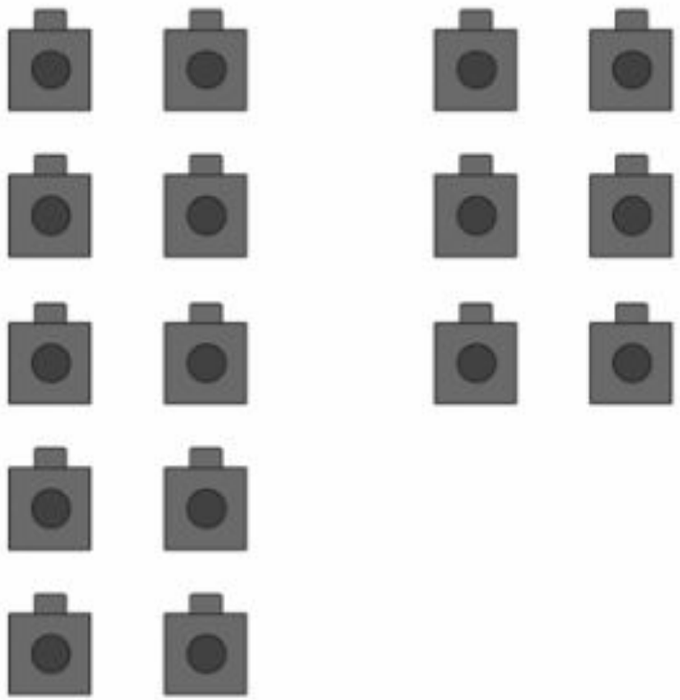

Total: 16

# Answers

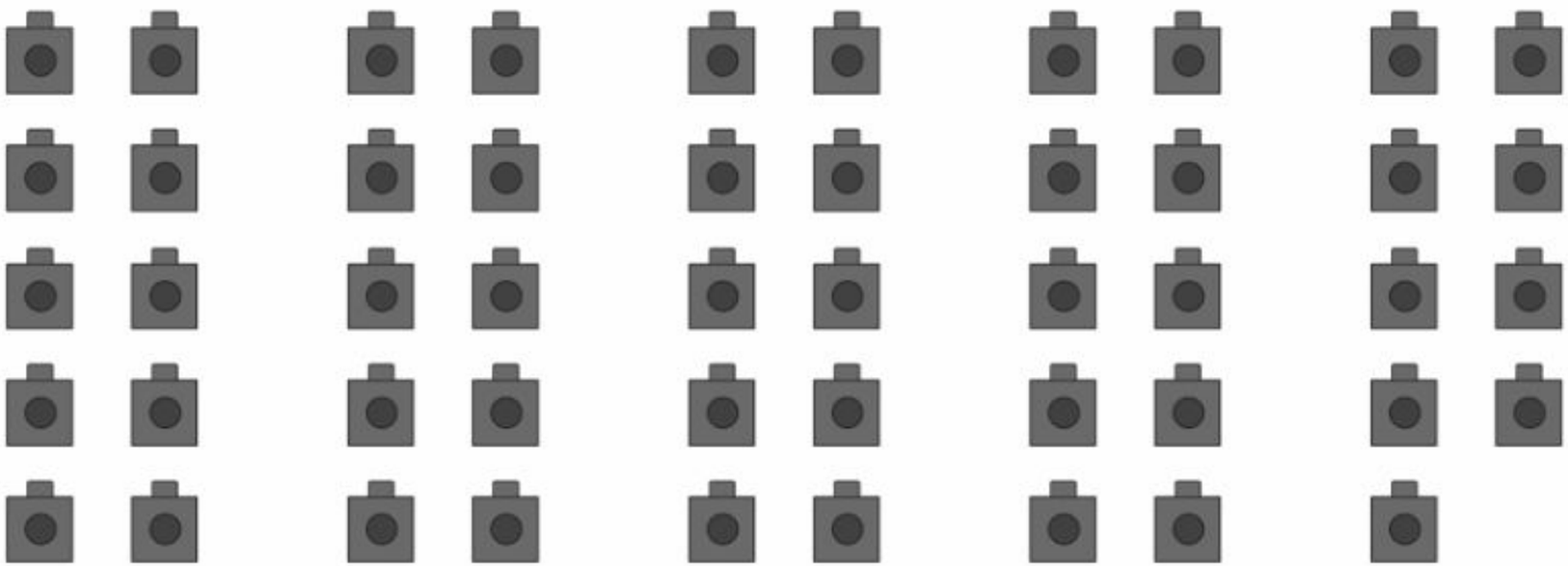

Total: 49