Maths

# To compare numbers within 100 using a place value chart.

Mrs Bramble & Miss Sidhu

# Independent Task

## Task 1

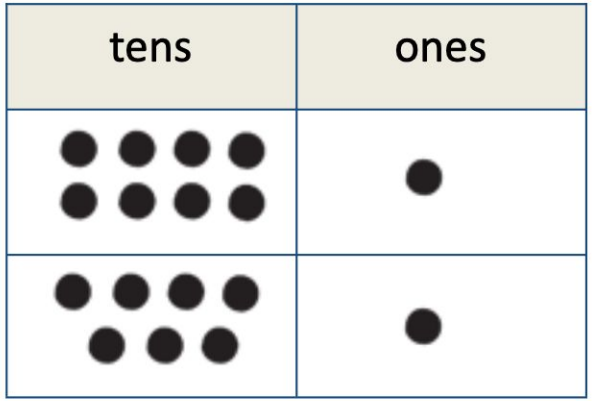


=

| tens | ones |
|---|---|
| | 1 |
| 7 | |

☐ is **less** than ☐

# Independent Task

## Task 2

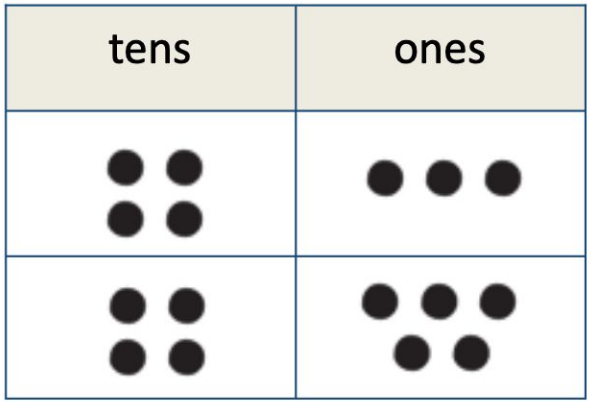


=

| tens | ones |
|---|---|
| | |
| 4 | 5 |

☐ is **less** than ☐

# Independent Task

## Task 3

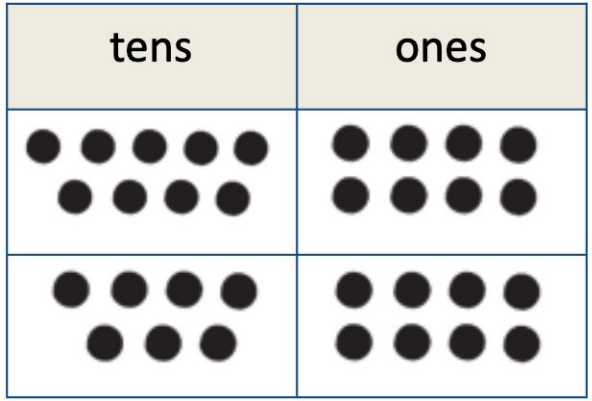


=

| tens | ones |
| --- | --- |
| | |
| | |

☐ is **greater** than ☐

# Answers

## Task 1

| tens | ones |
|---|---|
| 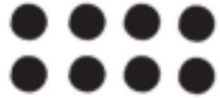 | 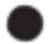 |
| 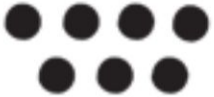 | 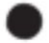 |

=

| tens | ones |
|---|---|
| 8 | 1 |
| 7 | 1 |

71 is **less** than 81

# Answers

## Task 2

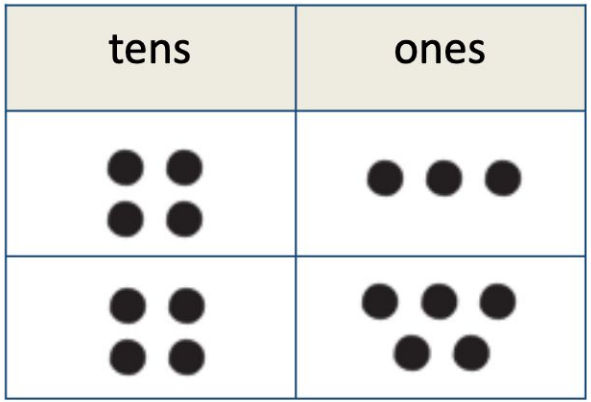


=

| tens | ones |
|---|---|
| 4 | 3 |
| 4 | 5 |

43 is **less** than 45

# Answers

## Task 3

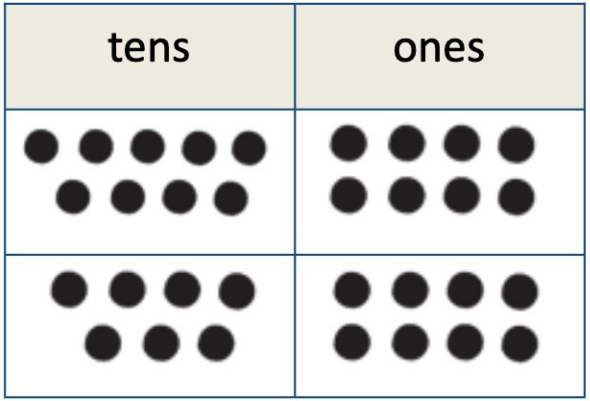


=

| tens | ones |
|---|---|
| 9 | 8 |
| 7 | 8 |

98 is **greater** than 78