Mathematics

Solving comparison problems

Mrs Bramble and Miss Sidhu

Independent Task

Halima has 8 marbles. Ben has 3 fewer marbles than Halima. How many marbles does Ben have?

□ - □ = □

□ + □ = □

Create addition and subtraction equations for this word problem.

Independent Task

Pippa has 8 marbles. She has 3 fewer marbles than Paul. How many marbles does Paul have?

□ - □ = □

□ + □ = □

Create addition and subtraction equations for this word problem.

Support

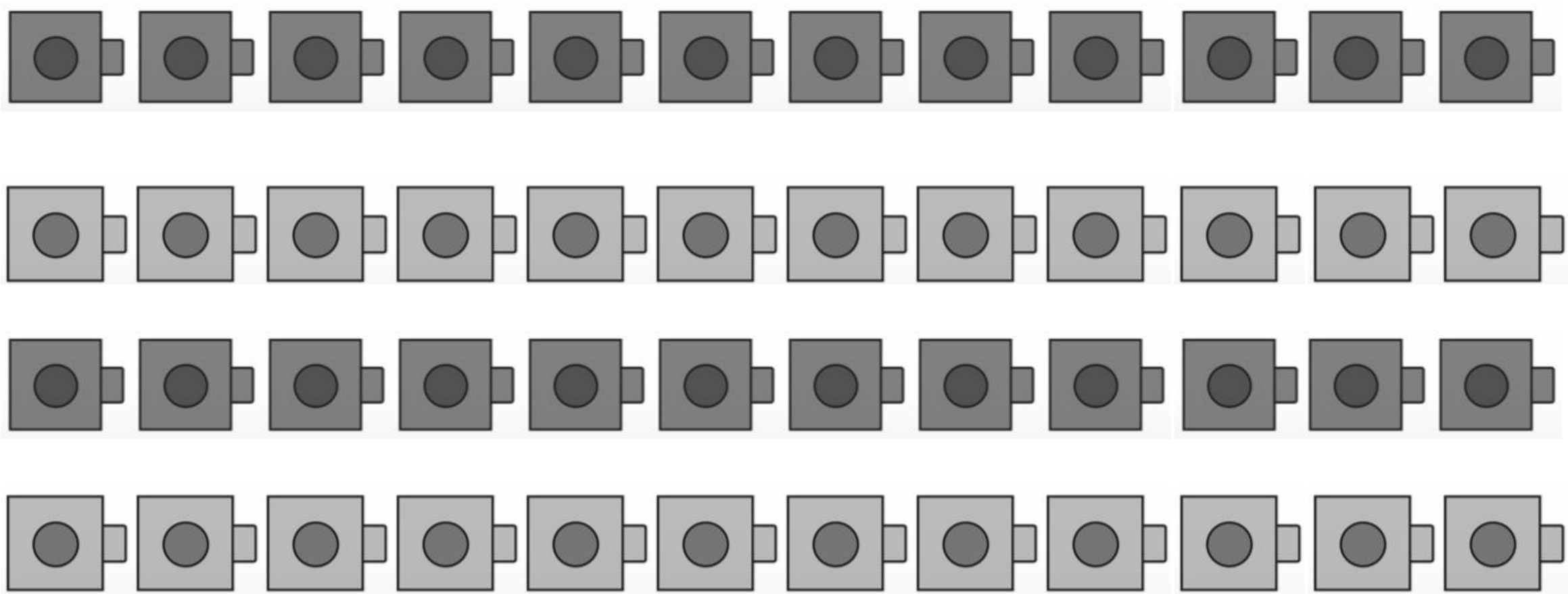

Support

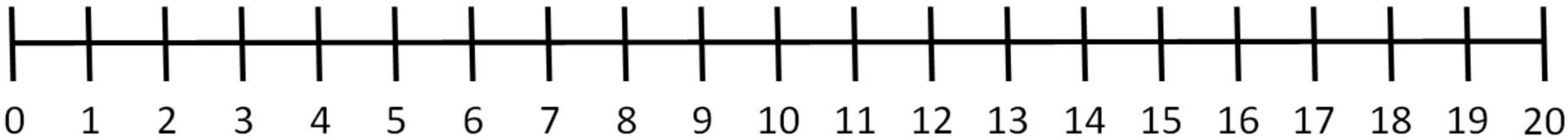
0 1 2 3 4 5 6 7 8 9 10 11 12 13 14 15 16 17 18 19 20

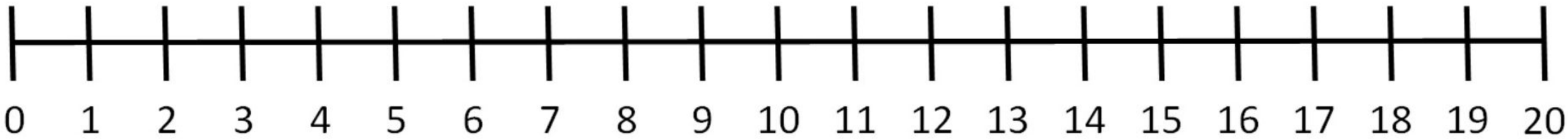
0 1 2 3 4 5 6 7 8 9 10 11 12 13 14 15 16 17 18 19 20