Mathematics

Fractions:
Fractions problem solving

Independent Task

Miss Parsons

Question 1

Calculate the perimeter of the shapes below.

a)

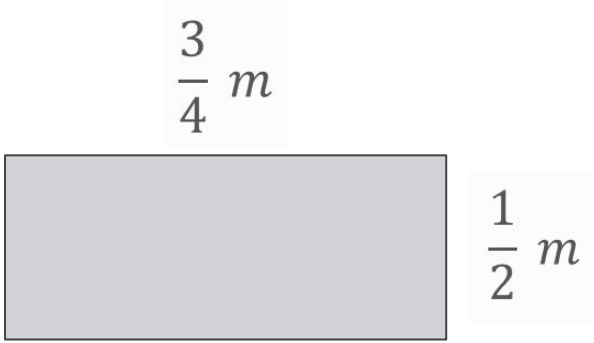

b)

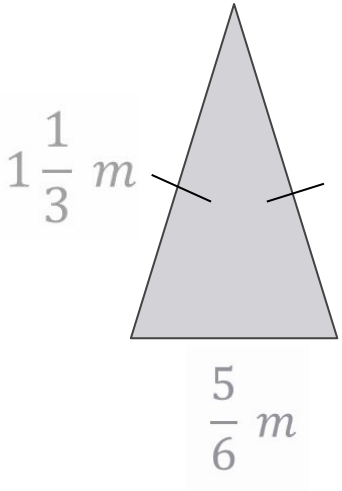

Question 2

Calculate the perimeter of the shapes below.

a)

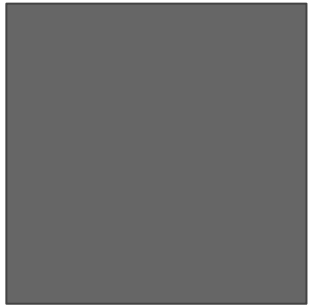

square

$1\frac{1}{2}\ cm$

b)

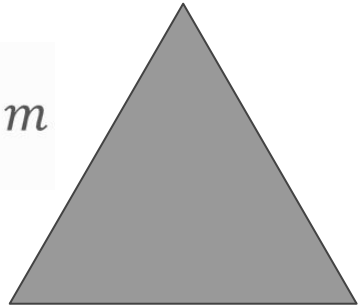

equilateral triangle

$\frac{5}{7}\ m$

Question 3

Use your knowledge of fractions and perimeter to help you to find the missing lengths on the shapes below.

a)

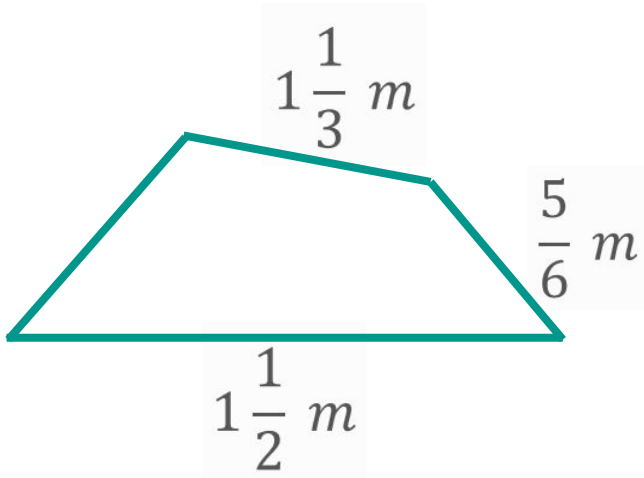

Perimeter = $5\frac{1}{3}\ m$

b)

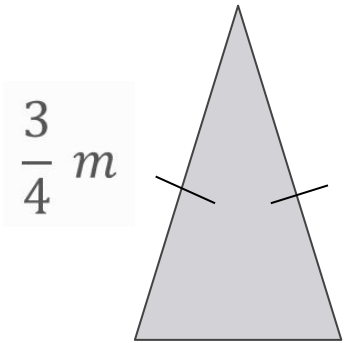

Perimeter = $2\frac{1}{6}\ m$