Mathematics

Solving word problems that involve litres
Lesson 3 of 10

Miss Jones

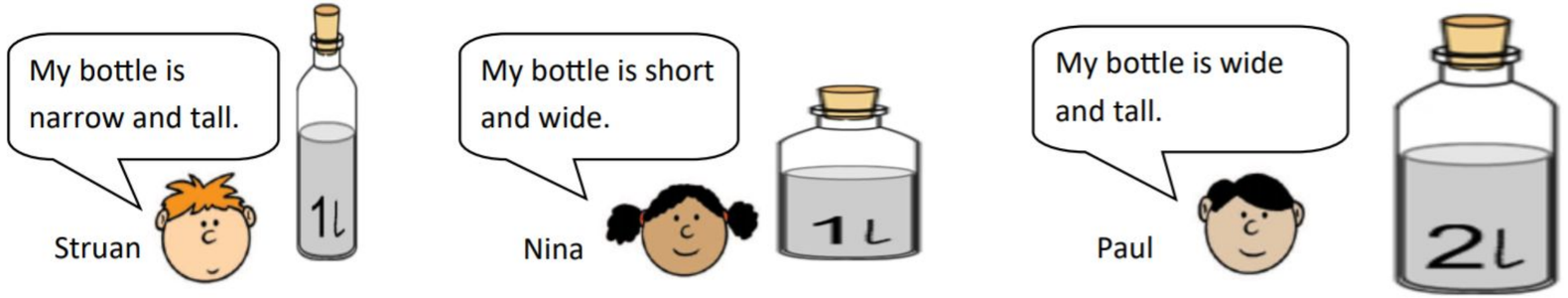

Who has the bottle with the most water?

How much water do Struan and Paul have altogether?

l

Sally drank 2 l of milk on Monday, used 3 l of milk when baking on Tuesday and spilt 1 l of milk on Wednesday.

How many litres of milk did Sally use altogether?

l

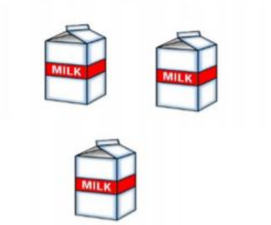

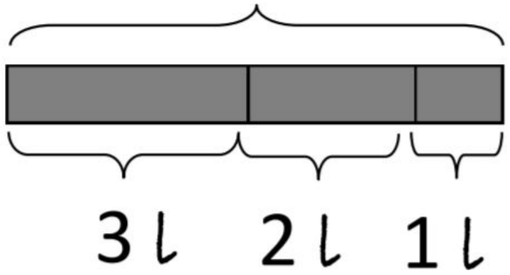

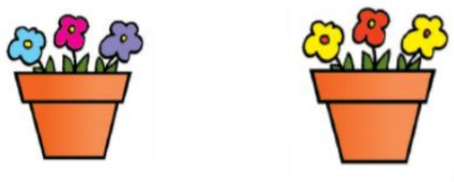

Wilmer and his brother had 17 ℓ of water. They used 8 ℓ of the water to water the plants. How much water do they have left?

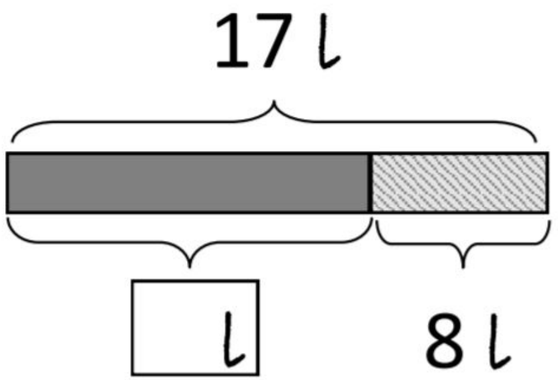

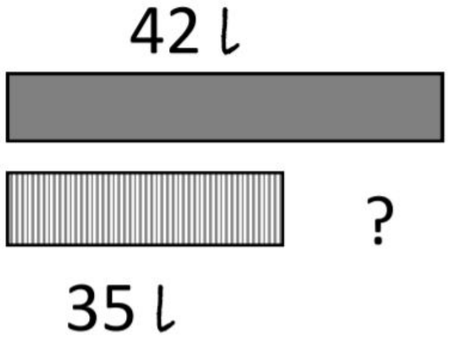

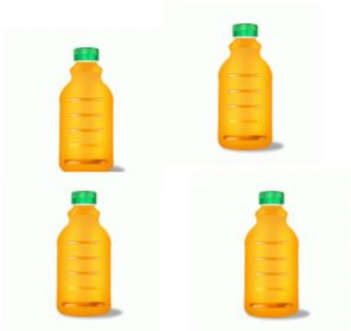

Tess had 35 ℓ of orange juice in her shop. Jack had 42 ℓ in his shop. How much more orange juice did Jack have than Tess?

ℓ