Mathematics

Year 6

Missing angles and length:
Find the value of missing angles in triangles.

Independent Task

Miss Parsons

Question 1

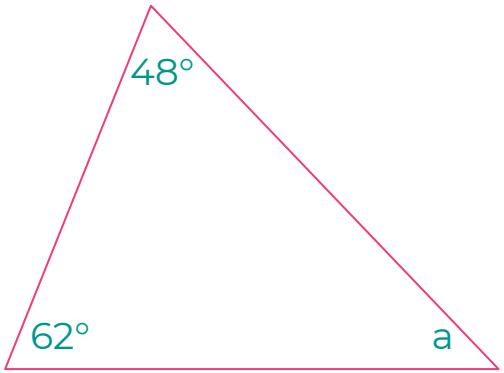

Calculate the value of angle a.

Question 2

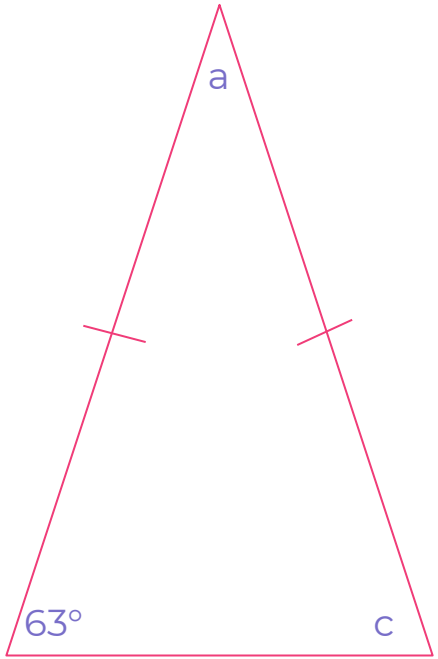

Calculate the value of angles a and c.

Question 3

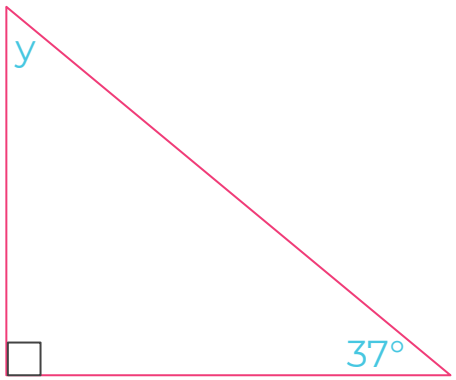

Calculate the value of angle y.

Question 4

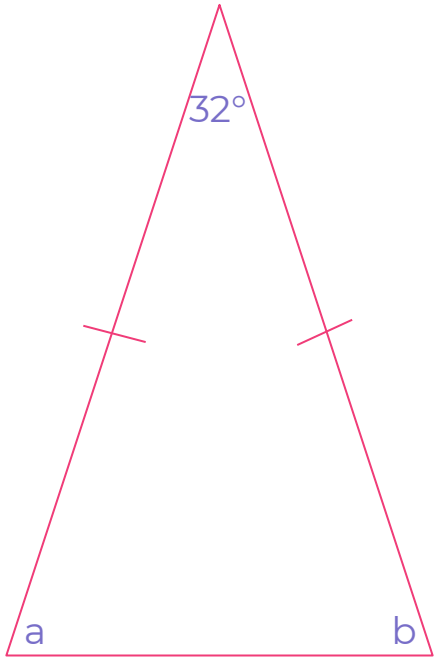

Calculate the value of angles a and b.

Question 5

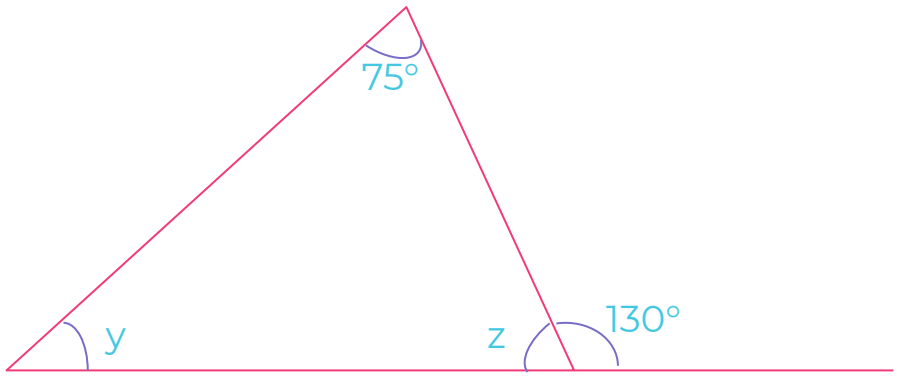

Calculate the value of angles y and z.

Hint: start off by finding the value of angle z.