Numeracy: Number - Building Understanding

Reinforcement of counting and comparing the number of objects to 5

Lesson 4 of 4

Helen

Counting individual objects

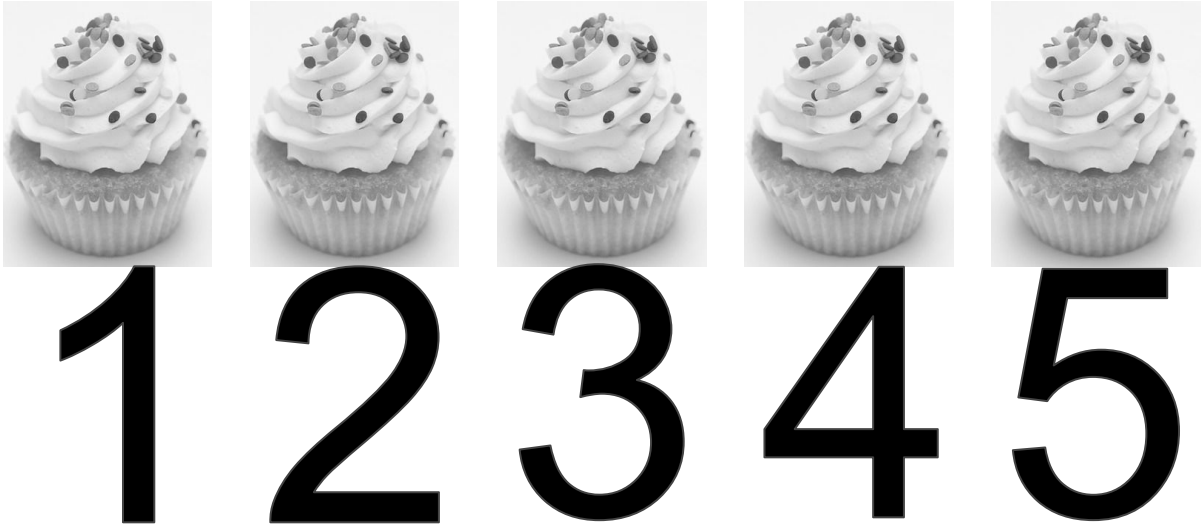

Images from Pixabay

Counting to 5

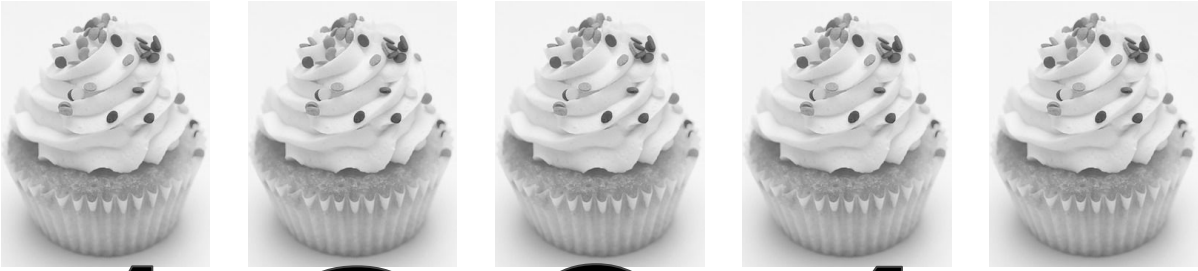

Which number is missing?

1 2 3 4

Images from Pixabay

Counting to 5

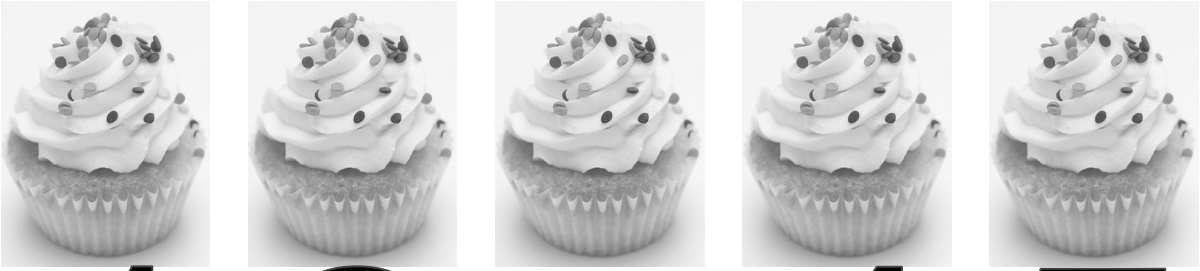

Which number is missing?

1 2 4 5

Images from Pixabay

Counting to 5

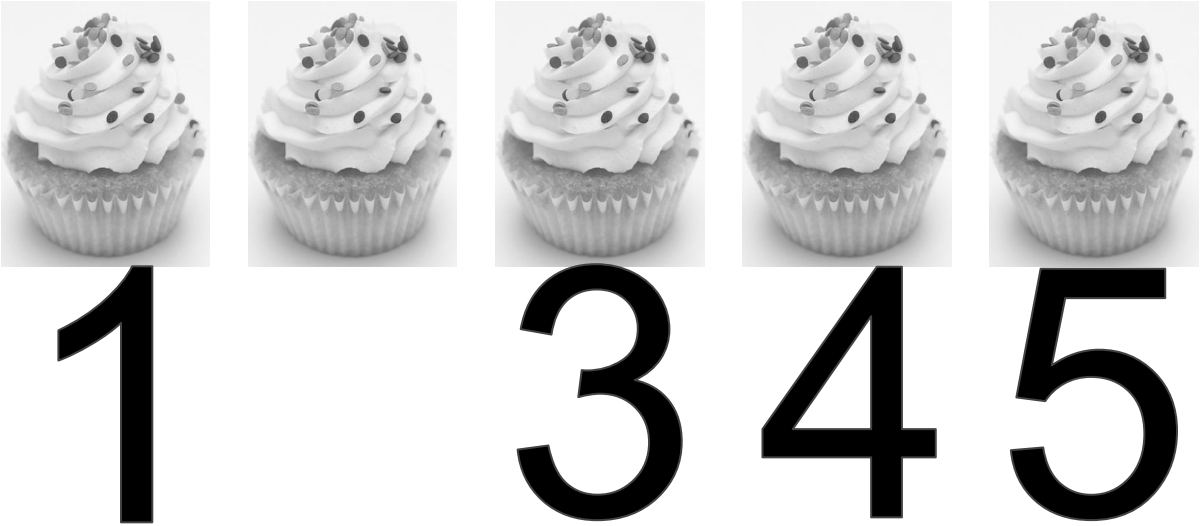

Which number is missing?

Images from Pixabay

Counting to 5

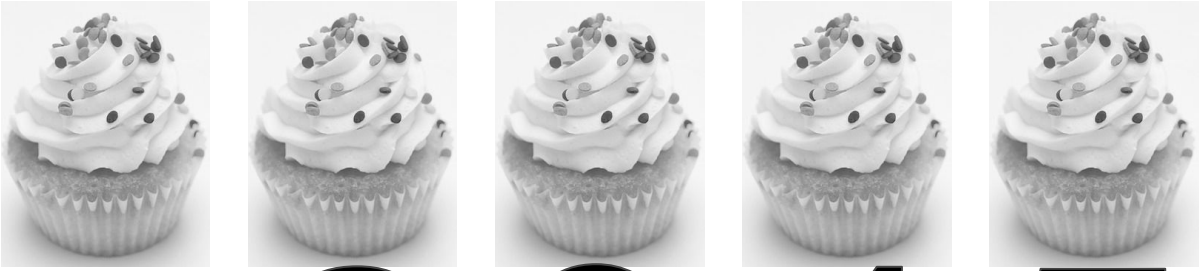

Which number is missing?

2 3 4 5

Images from Pixabay

Counting to 5

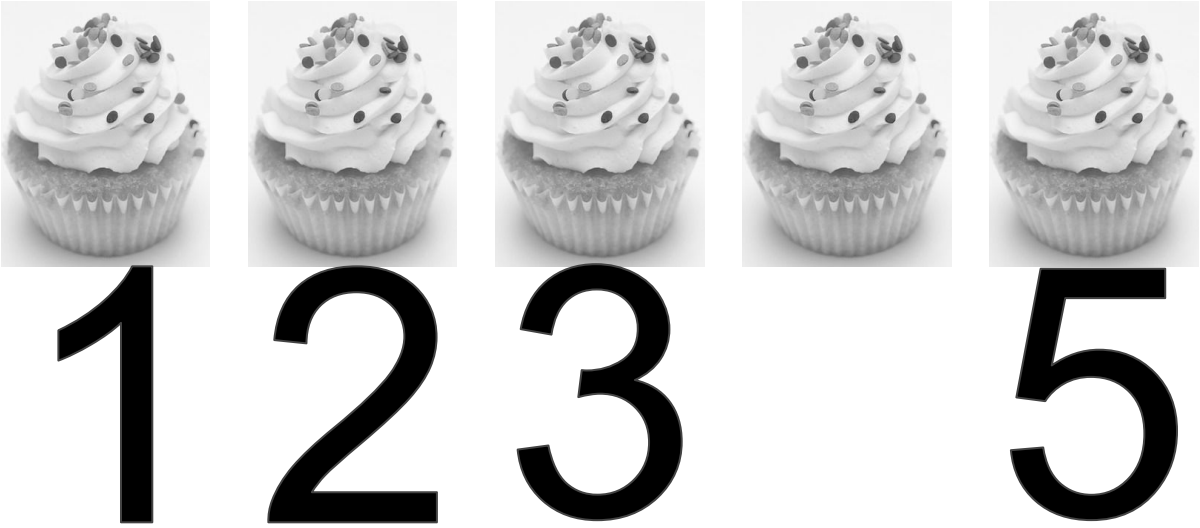

Which number is missing?

Images from Pixabay

Comparing groups of objects

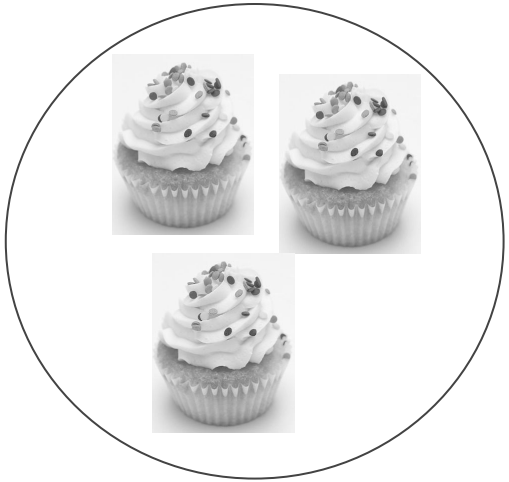

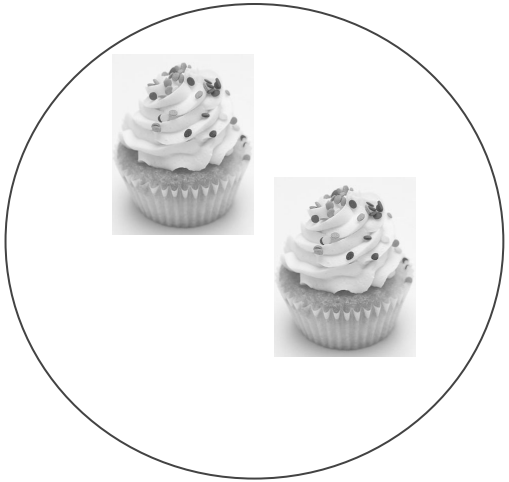

Which plate has more cakes?

Images from Pixabay

Comparing groups of objects

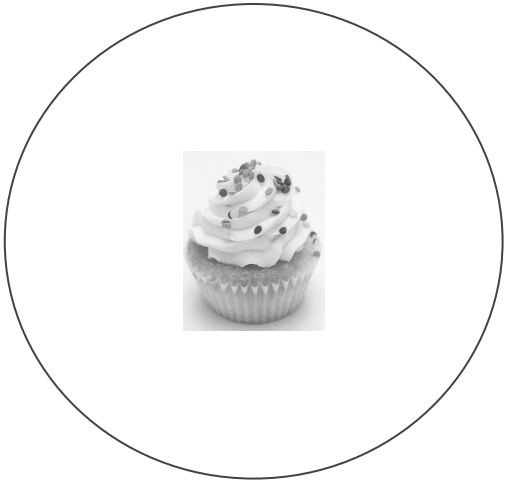

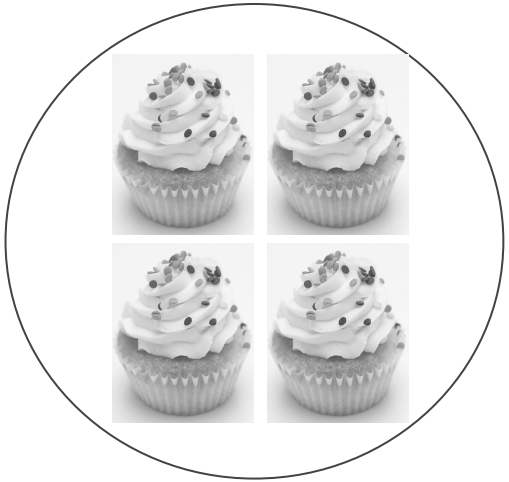

Which plate has more cakes?

Images from Pixabay

Comparing groups of objects

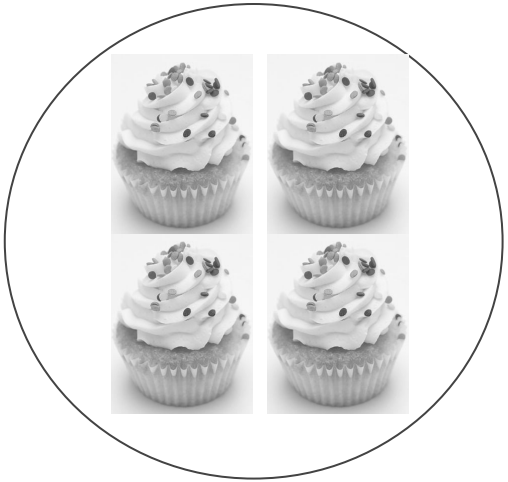

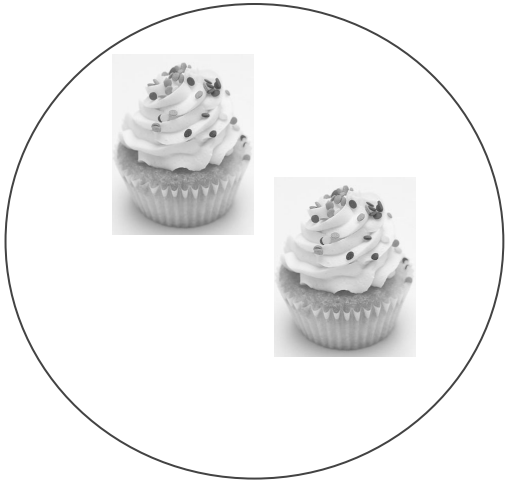

Which plate has less cakes?

Images from Pixabay

Comparing groups of objects

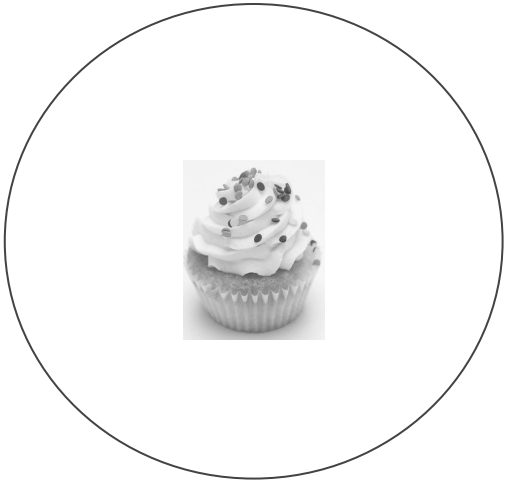

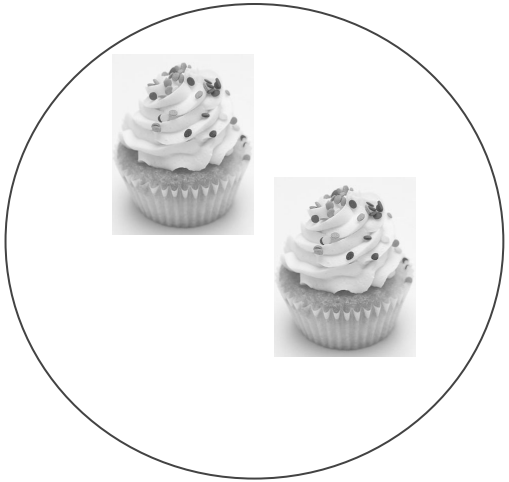

Which plate has less cakes?

Images from Pixabay

A number story...

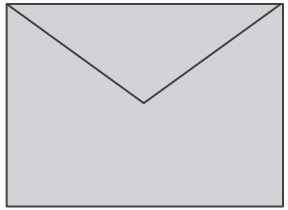

A postal worker has some letters to post.

A number story...

The postal worker wants to match the numbers on the envelopes to the correct houses.

Can you help?

Count out objects
Place your house pictures with the numerals in order from 1-5 Match the numerals on the envelopes to the numerals on the houses. Place the envelopes in a line under the correct house.

Which house has more post, 2 or 5?

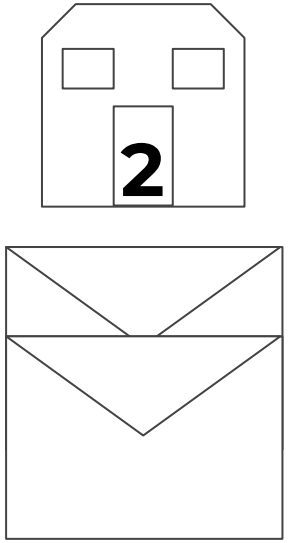

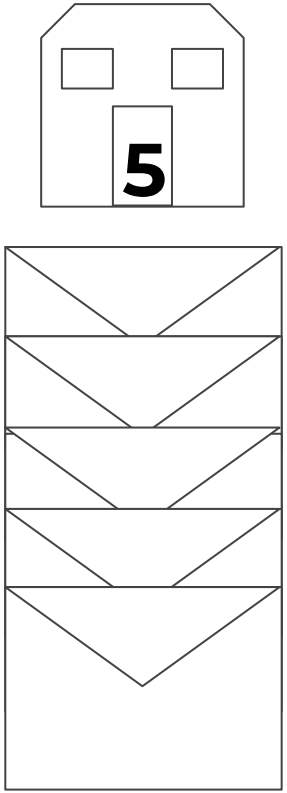

Which house has more post, 1 or 4?

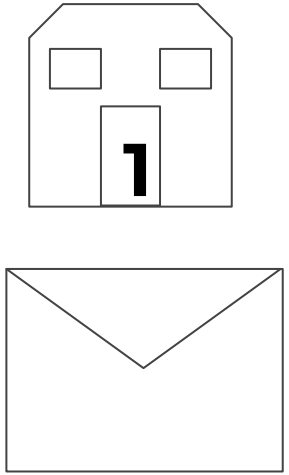

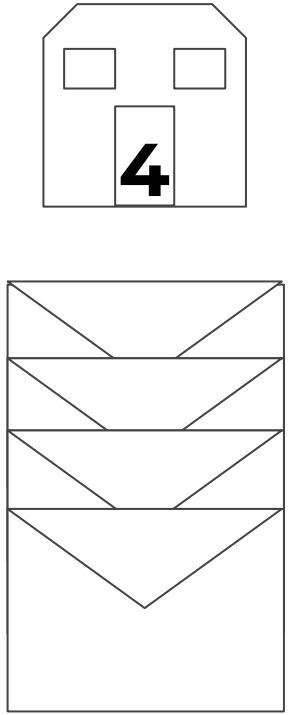

Which house has less post, 2 or 4?

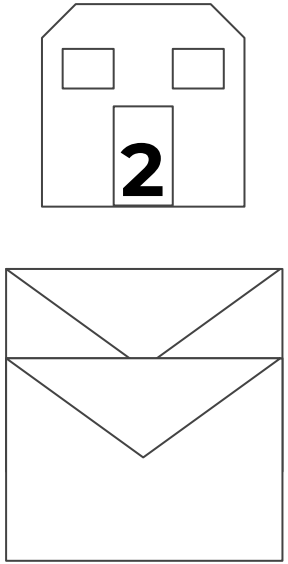

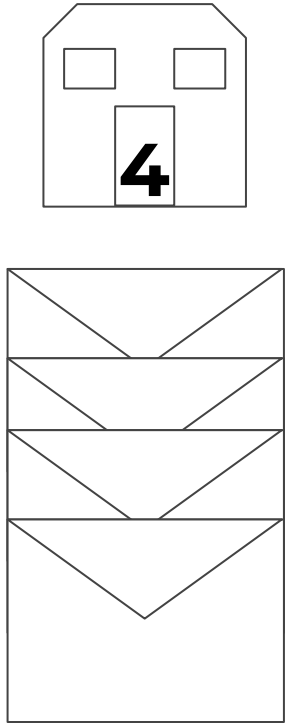

Which house has less post, 3 or 5?

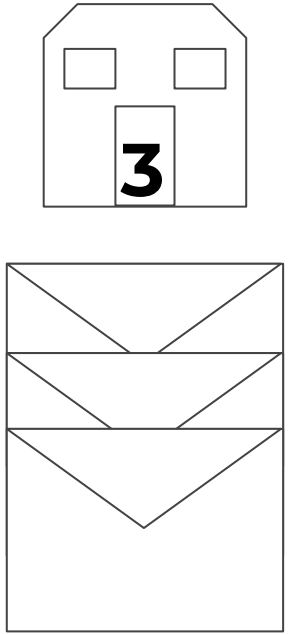

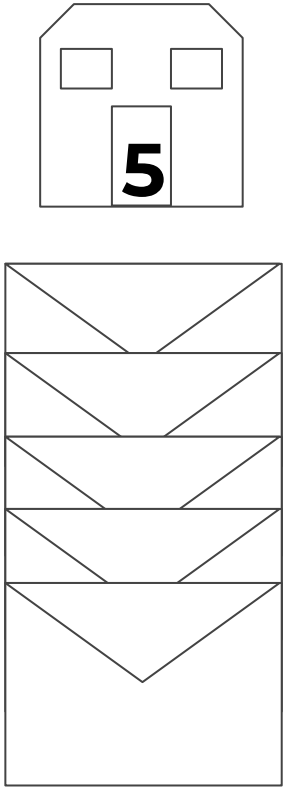

Which house has more post, 1 or 5?

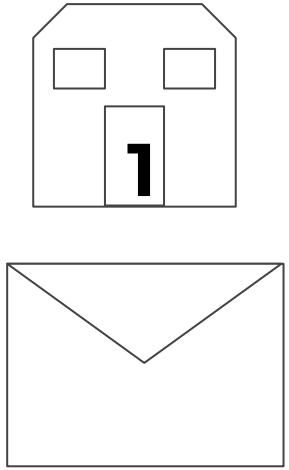

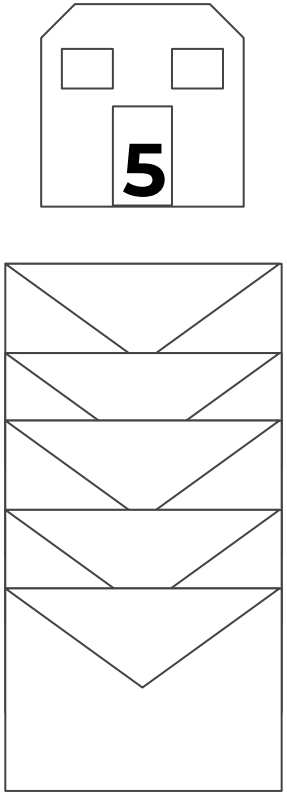

Which house has less post, 4 or 5?

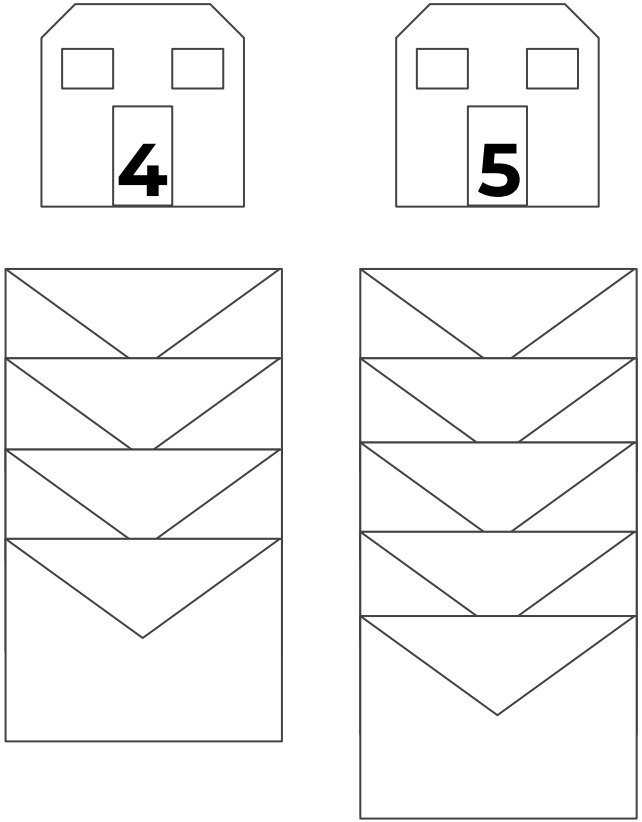

Numeracy: Number - Building Understanding

Lesson 4: Reinforcement of number unit

Make it easier

- Use 3 houses with numerals 1-3 on the houses and envelopes.
- When comparing the number of envelopes, place each envelope against a number line to guide your counting.

Numeracy: Number - Building Understanding

Lesson 4: Comparing groups of objects

Make it harder

- Choose 1 house and identify a house that has more post and a house that has less post.
- Is this possible for all 5 houses?
- Choose 3 houses and compare the number of envelopes with each house - which has more/less?

Numeracy: Number - Building Understanding

Lesson 4: Comparing groups of objects

More ideas

- Label 5 bowls each with a numeral 1-5 and place in order.
- Count out the correct number of sweets into each bowl to match the numeral.
- Choose 2 bowls and compare the number of sweets in each bowl - which has more/less?

Share your work with Oak National

If you'd like to, please ask your parent or carer to share your work on **Instagram**, **Facebook** or **Twitter** tagging **@OakNational** and **#LearnwithOak**