Maths

Know the Cardinal Compass and the Three Rules of Bearings

Teacher name

Cardinal compass and the three rules of bearings

1.

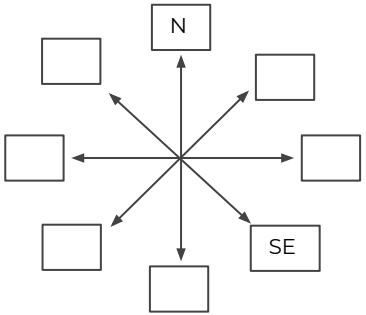

Complete the compass.

2. Is each statement true or false?

- Bearings are measured anti-clockwise from north
- Bearings are recorded using three digits

3. In each diagram, what is the bearing of B from A?

a)

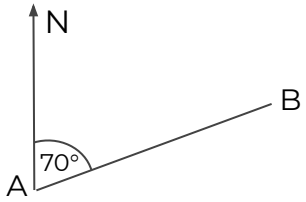

b)

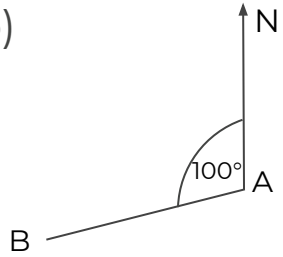

c)

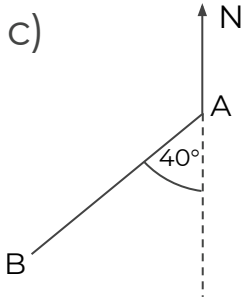

Answers

Cardinal compass and the three rules of bearings

1.

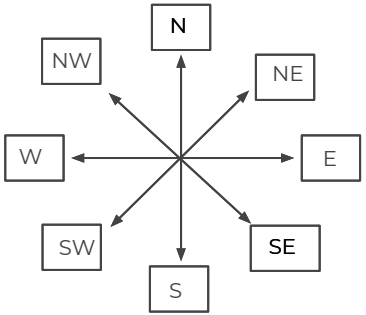

Complete the compass.

2. Is each statement true or false?

- Bearings are measured anti-clockwise from north False
- Bearings are recorded using three digits True

3. In each diagram, what is the bearing of B from A?

a)

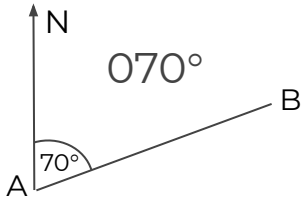

b)

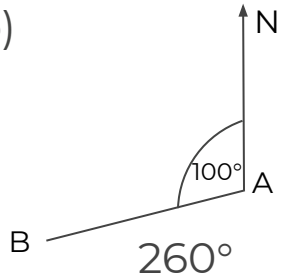

c)

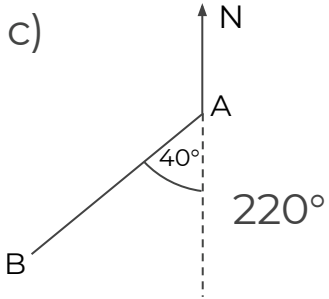