Angles and Shape:
To understand acute and obtuse angles

Main Independent Activity

Miss Brinkworth

Part A

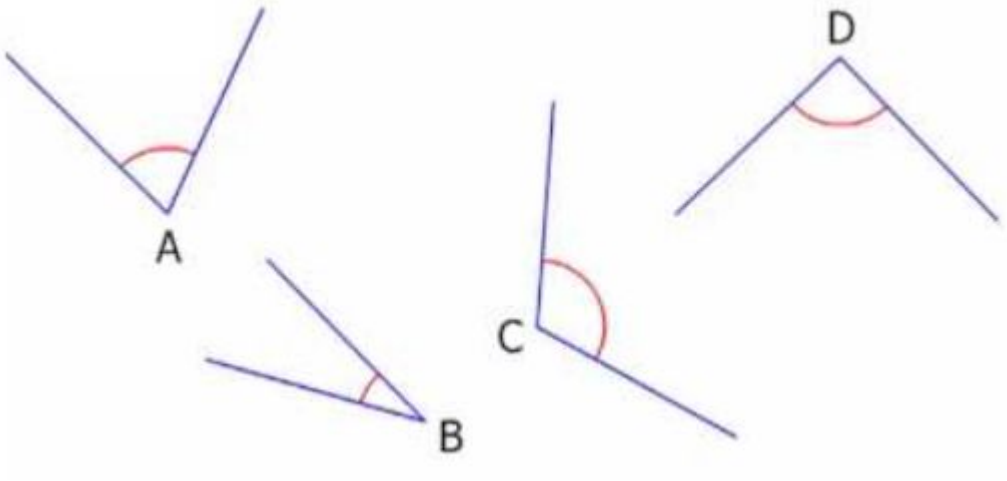

Q1 - Are these angles acute, obtuse or right-angle

A =

B =

C =

D =

Q2

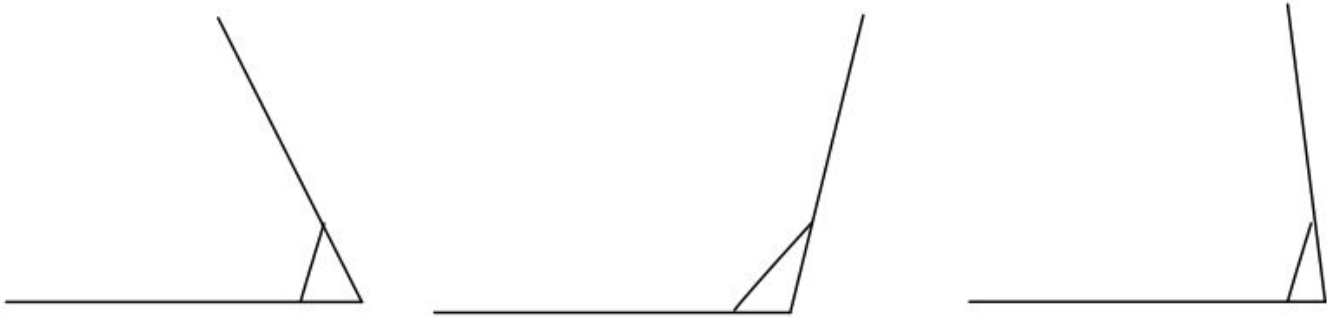

Find the obtuse angle here

Part B

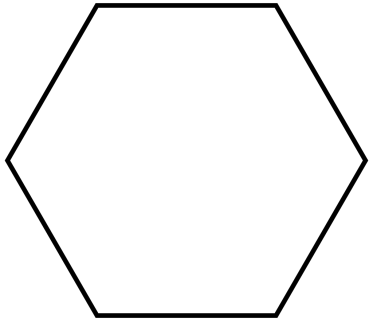

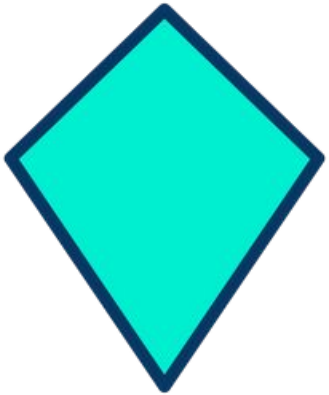

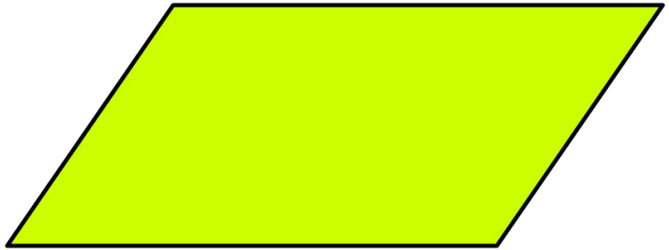

Look at these shapes and decide what each of the different angles are (acute, obtuse or right-angle)

Challenge - Can you draw a shape which has an acute angle, an obtuse angle and a right angle?