Mathematics

Counting in twos, fives and tens

Mrs Bramble and Miss Sidhu

Independent Task

1)

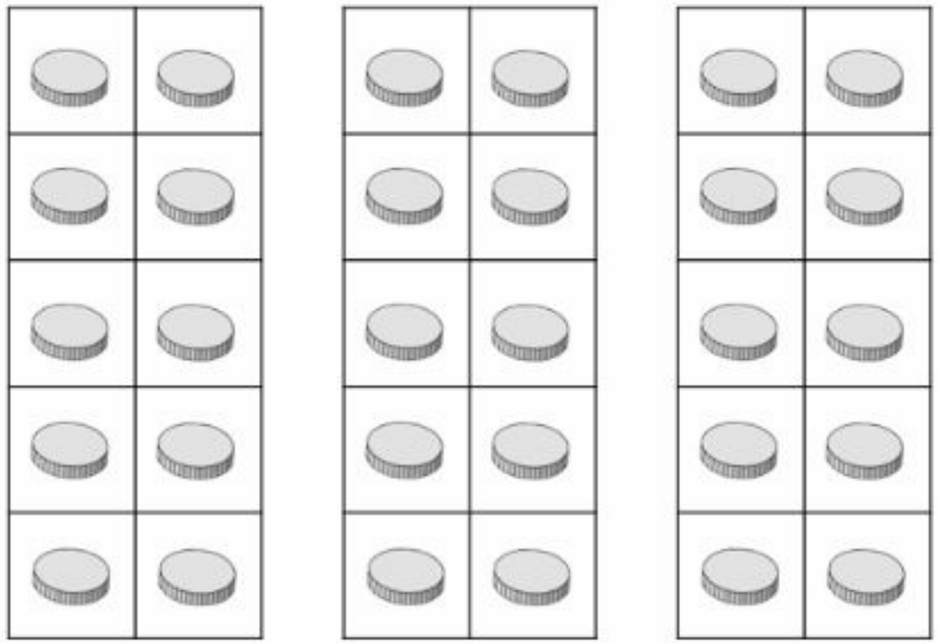

Total: ☐

Count the coins in either twos or fives and write the total in the box.

2)

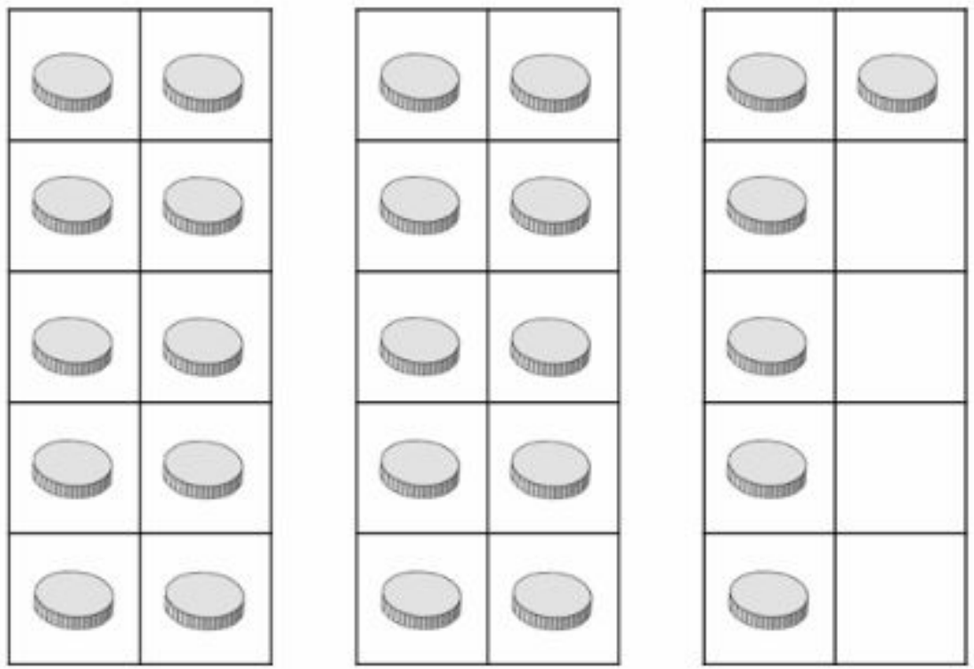

Total: ☐

Count the coins in either twos or fives and write the total in the box.

3)

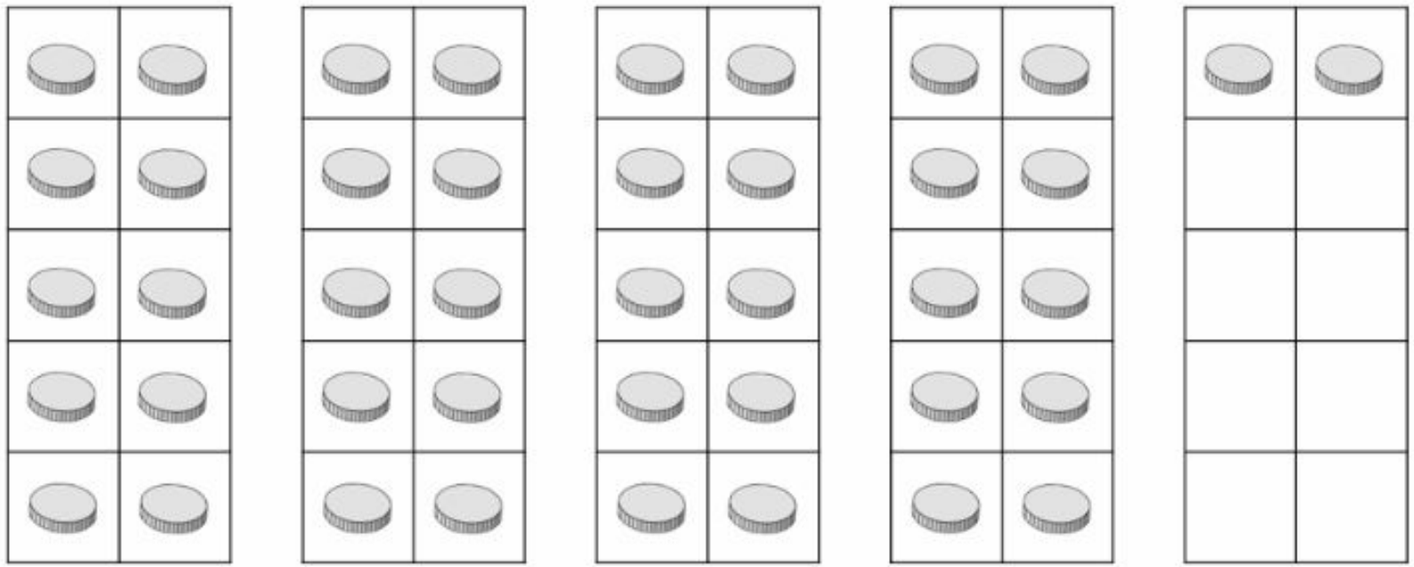

Total: ☐

Count the coins in either twos or fives and write the total in the box.

Challenge

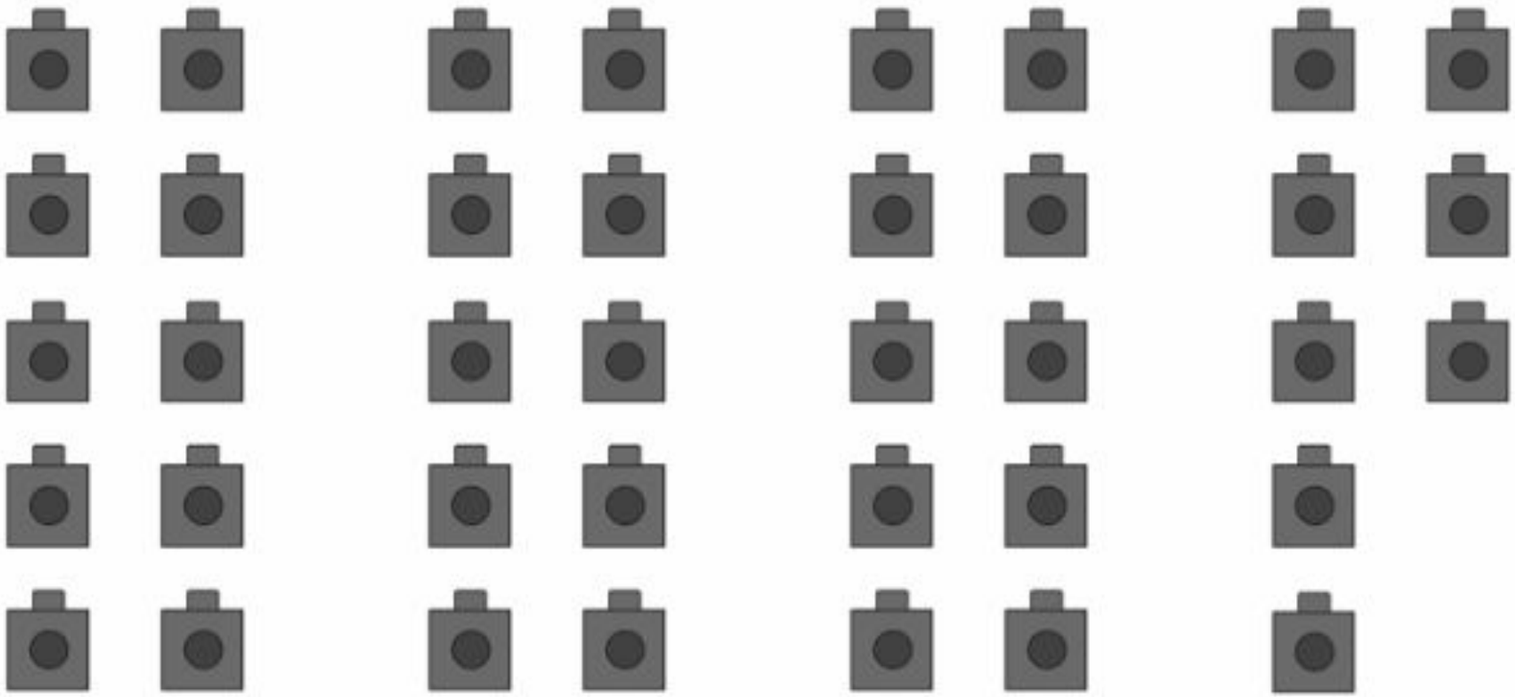

Total:

Support

1	2	3	4	5	6	7	8	9	10
11	12	13	14	15	16	17	18	19	20
21	22	23	24	25	26	27	28	29	30
31	32	33	34	35	36	37	38	39	40
41	42	43	44	45	46	47	48	49	50

Answers

1)

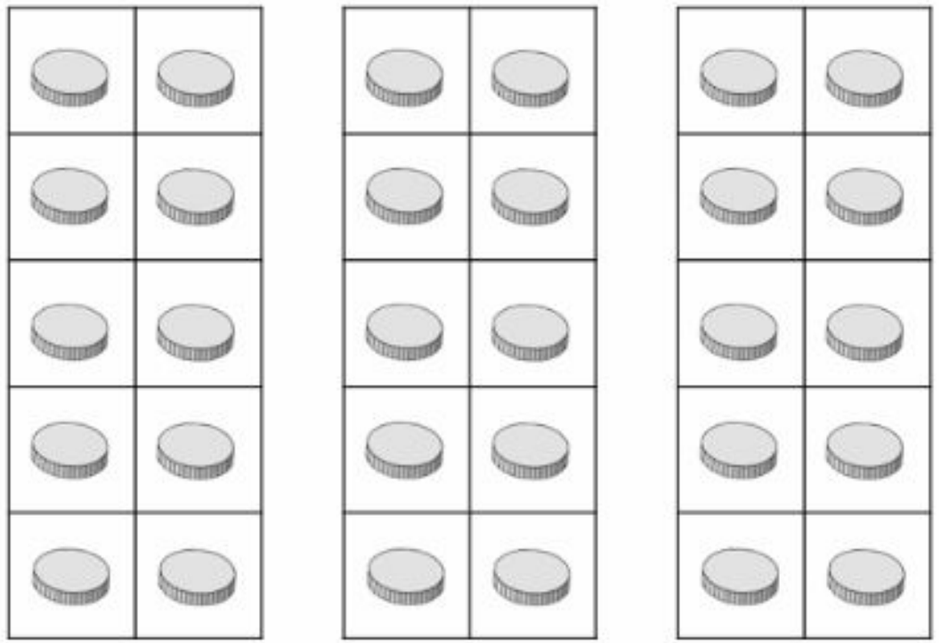

Total: 30

2)

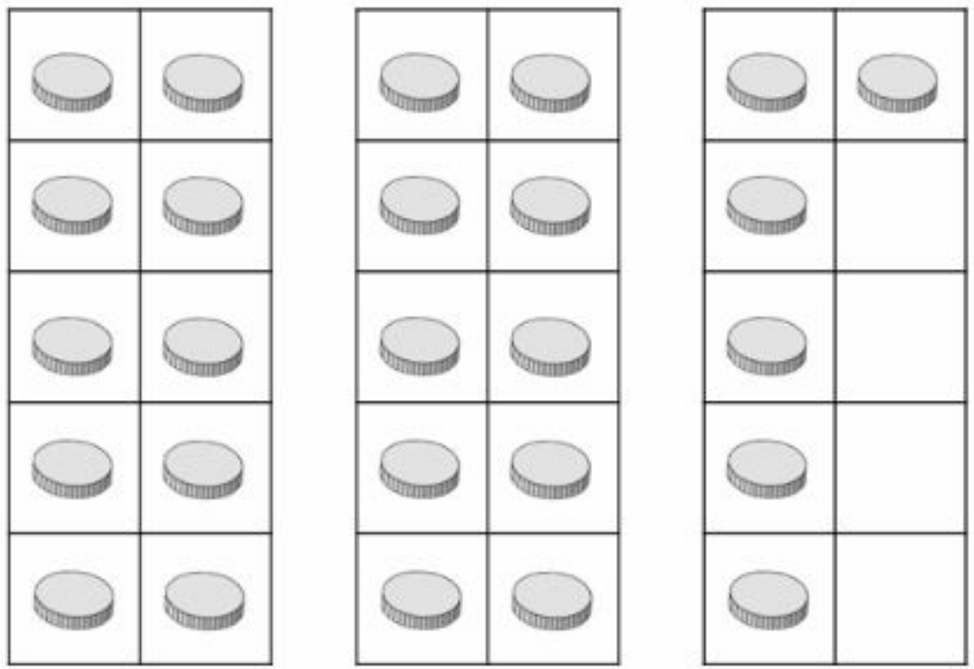

Total: 26

3)

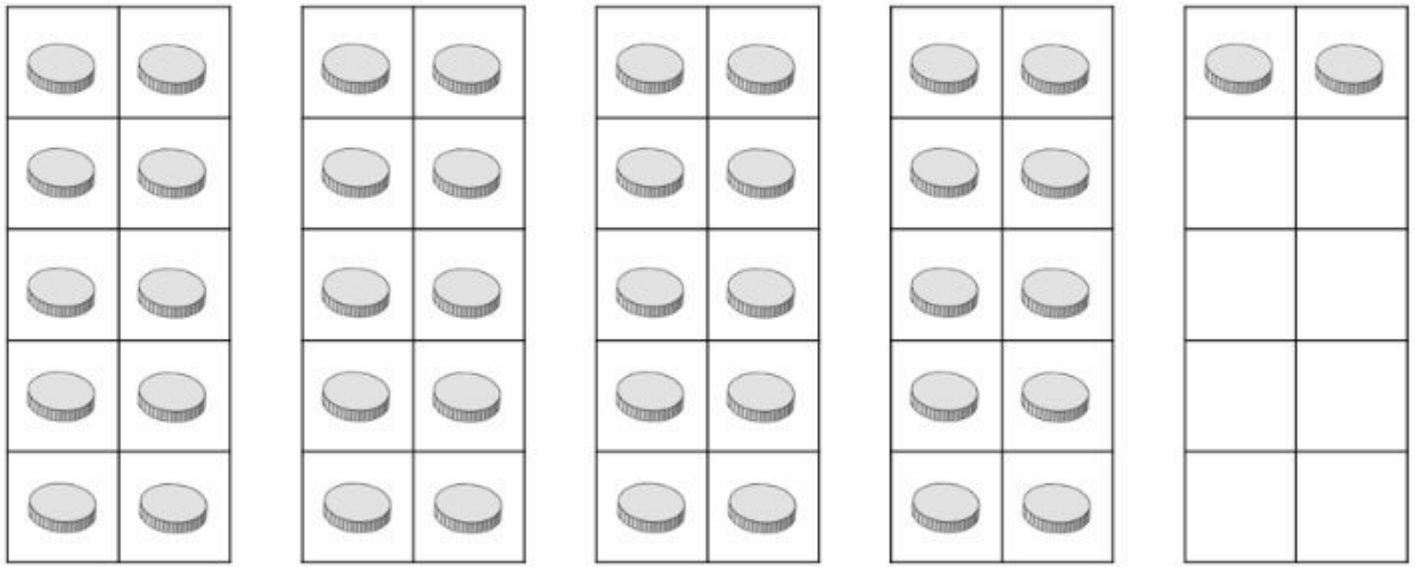

Total: 42

Challenge Answers

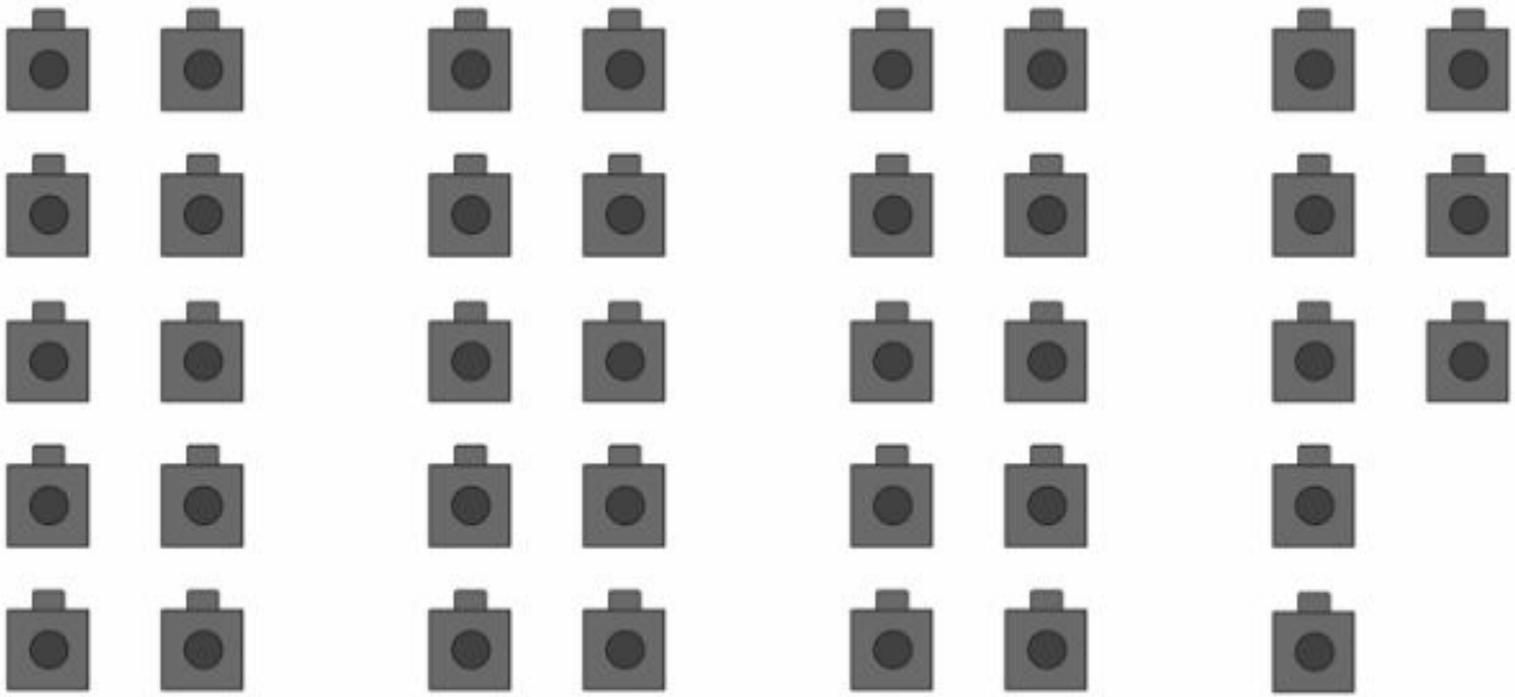

Total: 38