Reflecting in a Given Horizontal or Vertical Line

Maths

Miss Davies

Reflecting in a Given Horizontal or Vertical Line

1.

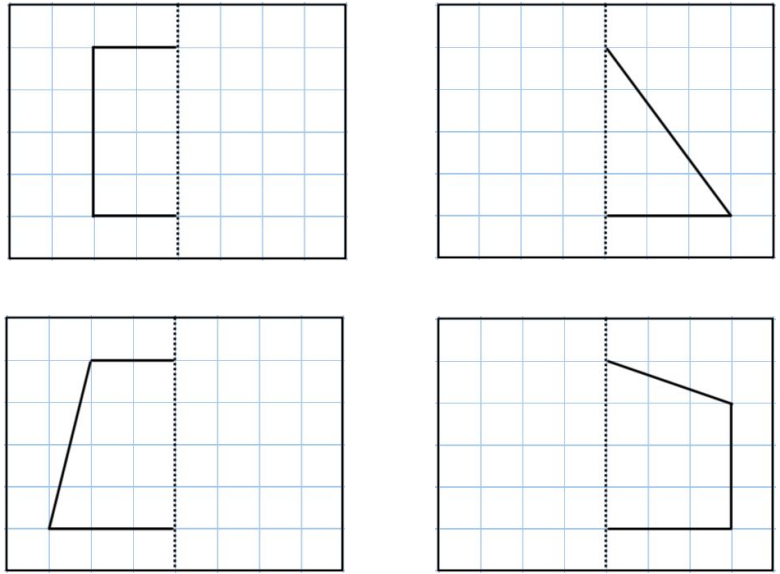

Reflect the shapes in the given lines. State the mathematical name for the resulting shapes.

2.

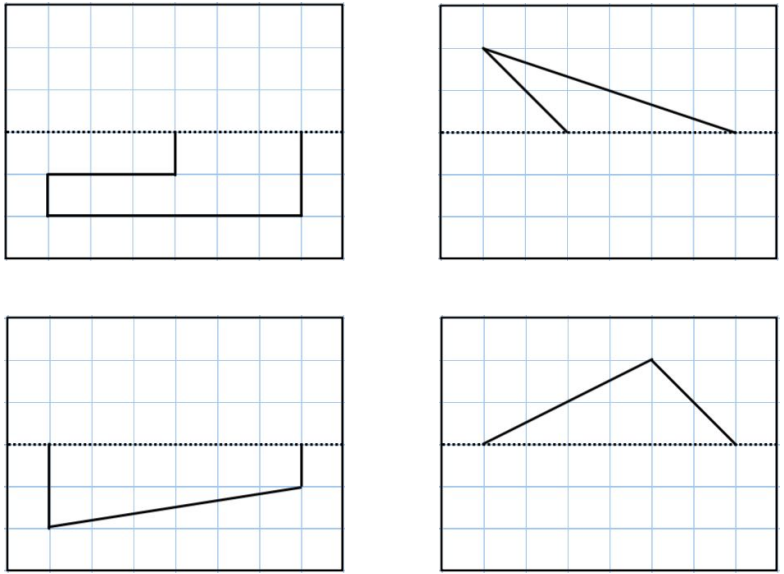

Reflect the shapes in the given lines. State the mathematical name for the resulting shapes.

Reflecting in a Given Horizontal or Vertical Line

3. Which of these images shows the correct reflection of shape A?

a)

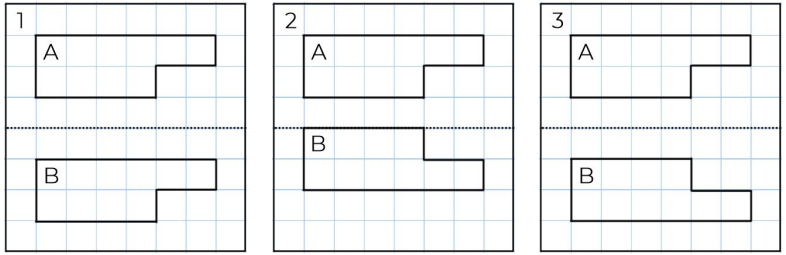

b)

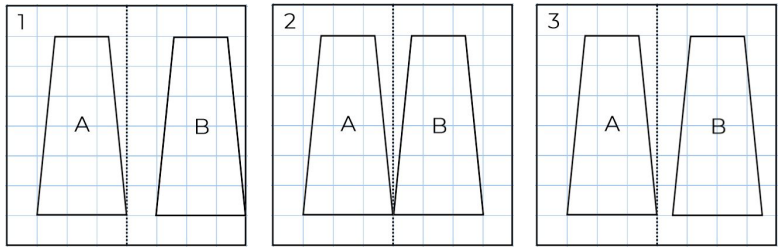

4.

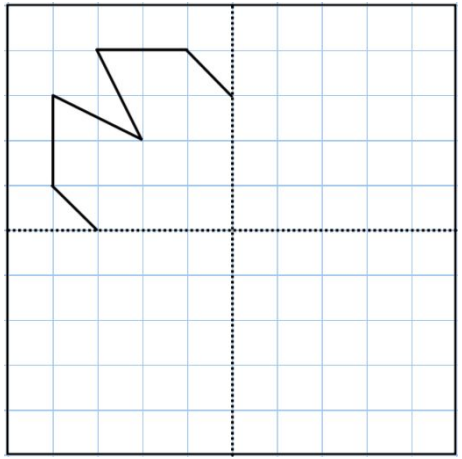

Reflect the shape into all four quadrants.

How many lines of symmetry does the completed shape have?

Answers

Reflecting in a Given Horizontal or Vertical Line

1. Reflect the shapes in the given lines. State the mathematical name for the resulting shapes.

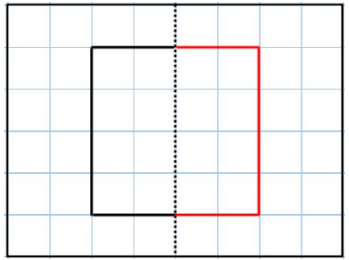

Square

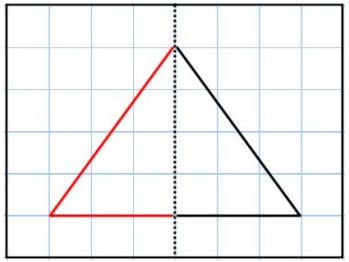

Isosceles Triangle

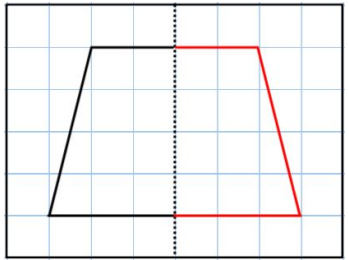

Trapezium

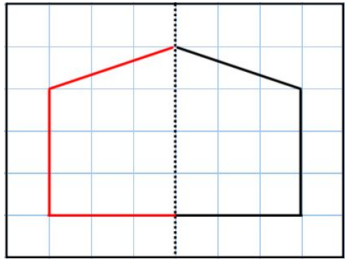

Pentagon

2. Reflect the shapes in the given lines. State the mathematical name for the resulting shapes.

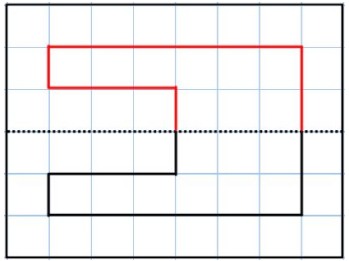

Compound Shape

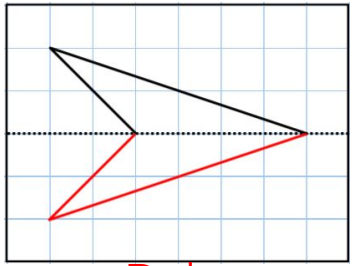

Delta

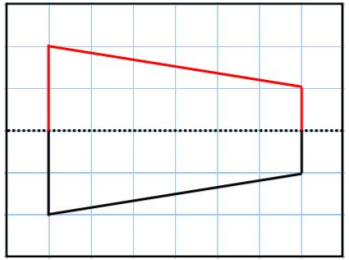

Trapezium

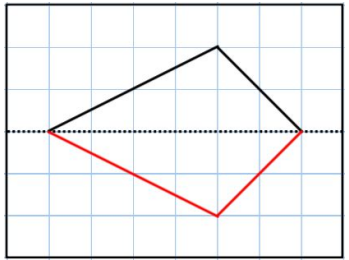

Kite

Reflecting in a Given Horizontal or Vertical Line

3. Which of these images shows the correct reflection of shape A?

a)

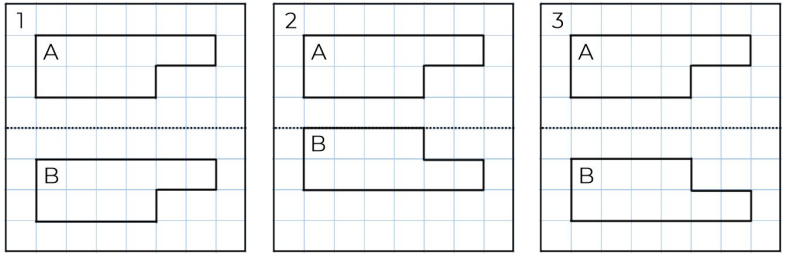

Image 3

b)

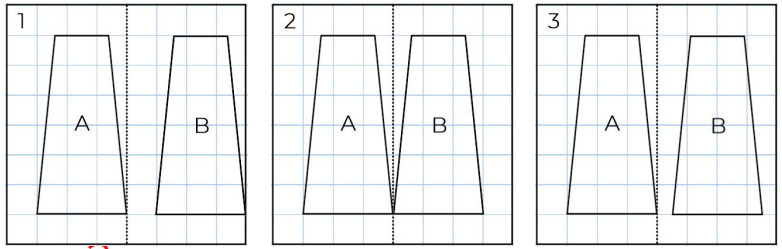

Image 2

4.

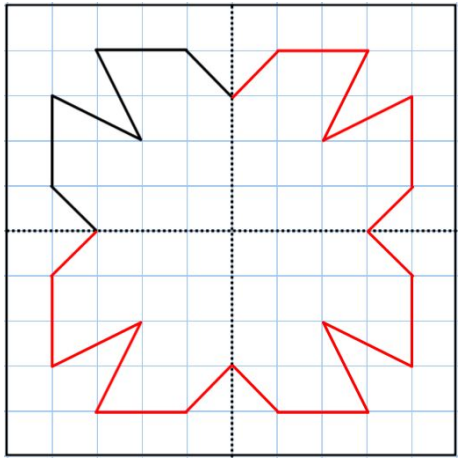

Reflect the shape into all four quadrants.

How many lines of symmetry does the completed shape have? 4