Maths

To explore addition and subtraction

Independent Task

Mrs Bramble & Miss Sidhu

Independent Task

Task 1

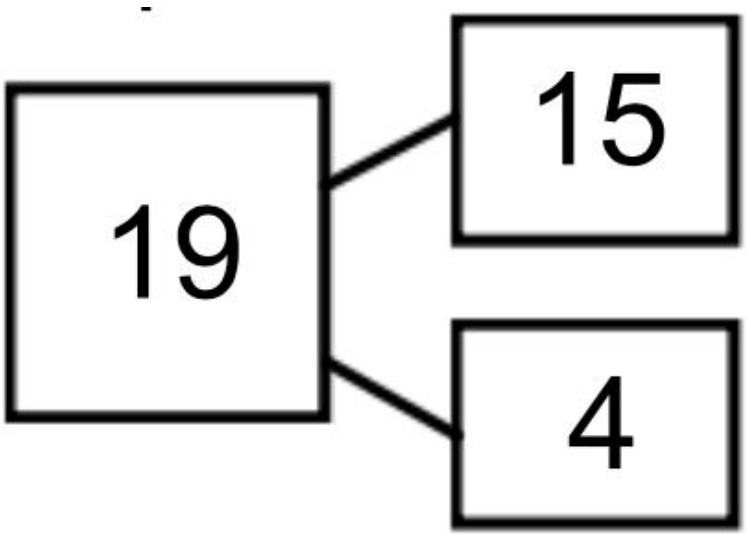

Can you find all the possible addition equations to represent these numbers?

Independent Task

Task 2

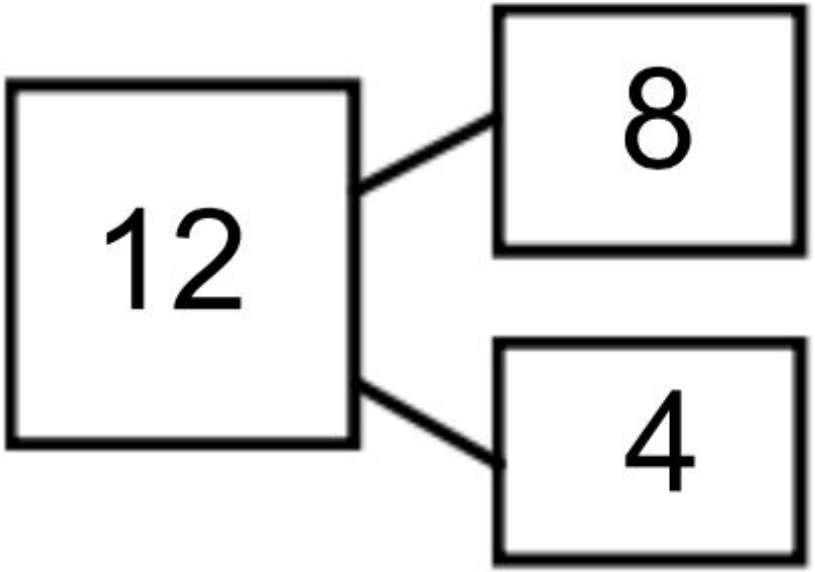

Can you find all the possible addition equations to represent these numbers?

Challenge: what about subtraction facts?

Independent Task

Support

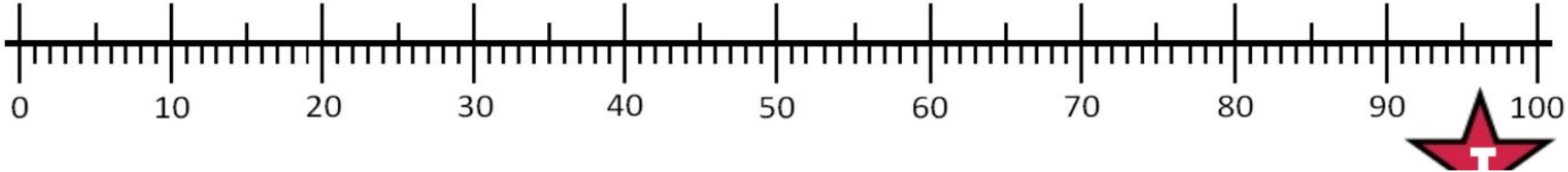

Independent Task

Support

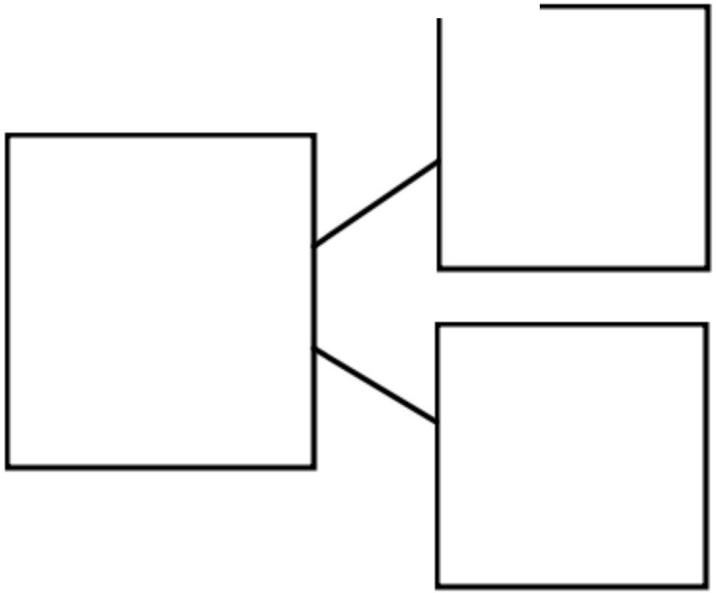

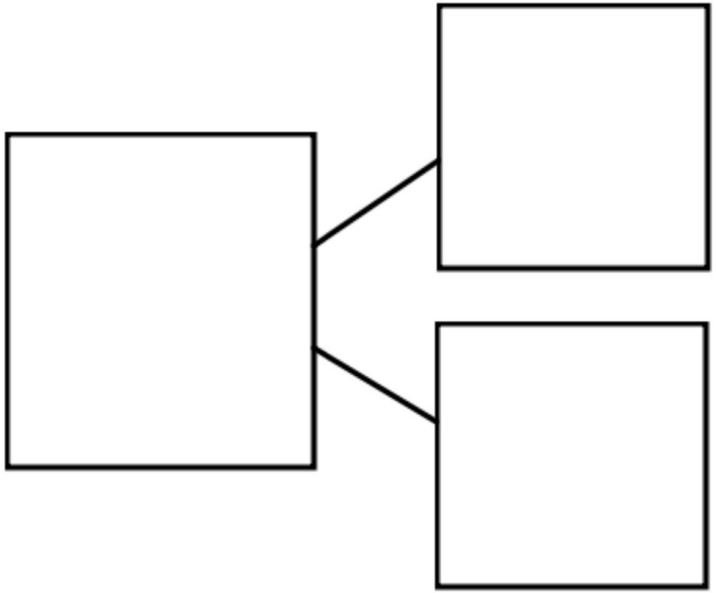

Answers

Task 1

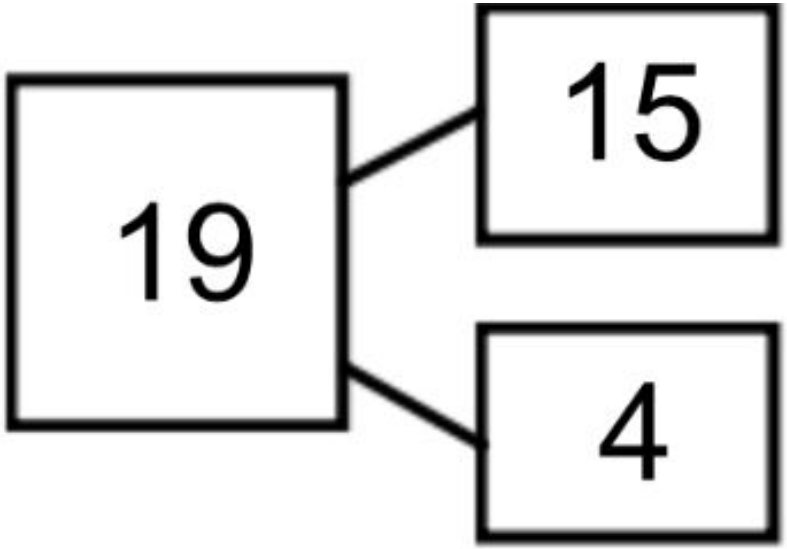

15 + 4 = 19

4 + 15 = 19

19 = 15 + 4

19 = 4 + 15

Answers

Task 2

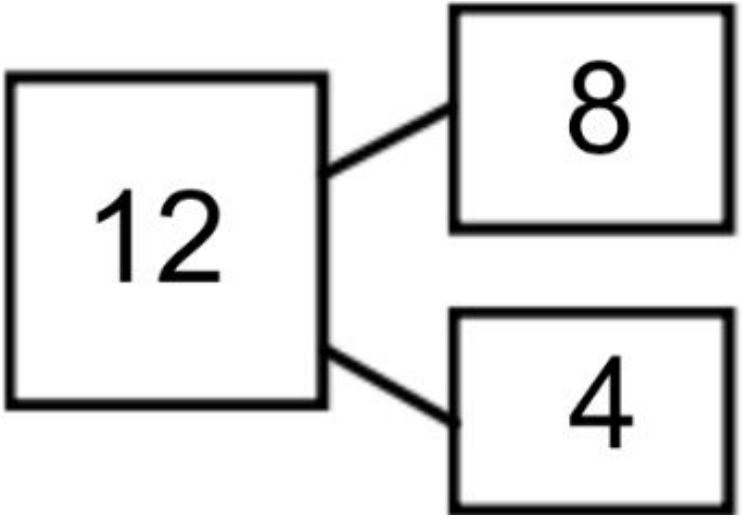

$8 + 4 = 12$

$4 + 8 = 12$

$12 = 8 + 4$

$12 = 4 + 8$