Reading and Understanding Pictograms Worksheet

Mathematics

Miss Brinkworth

Main task Part A

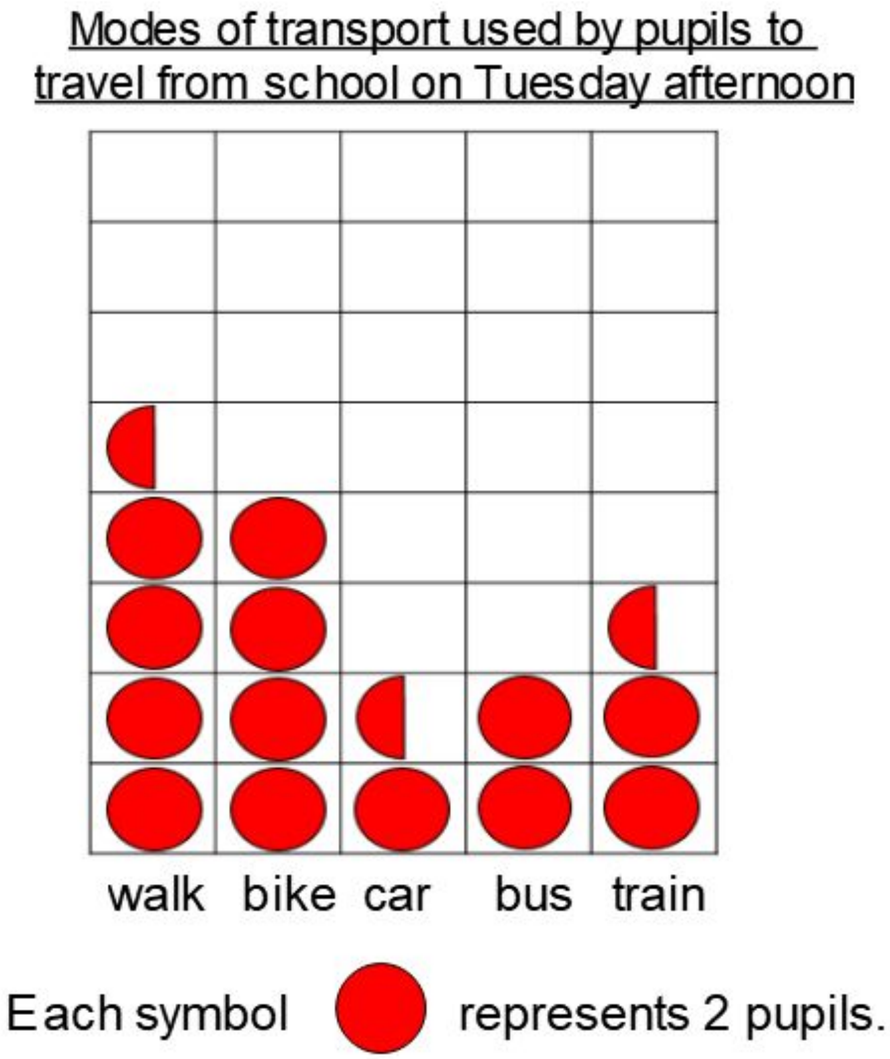

True or false?

1. 3 people travelled by car
2. Bus is the least popular mode of transport
3. 6 people travelled by train
4. 1 more person walked than went by bike
5. 2 more people went by train than by bus
6. Double the number of people went by bike than by bus

Challenge -

How many people were surveyed?

Why do you think most people walk to this school?

Main task part B

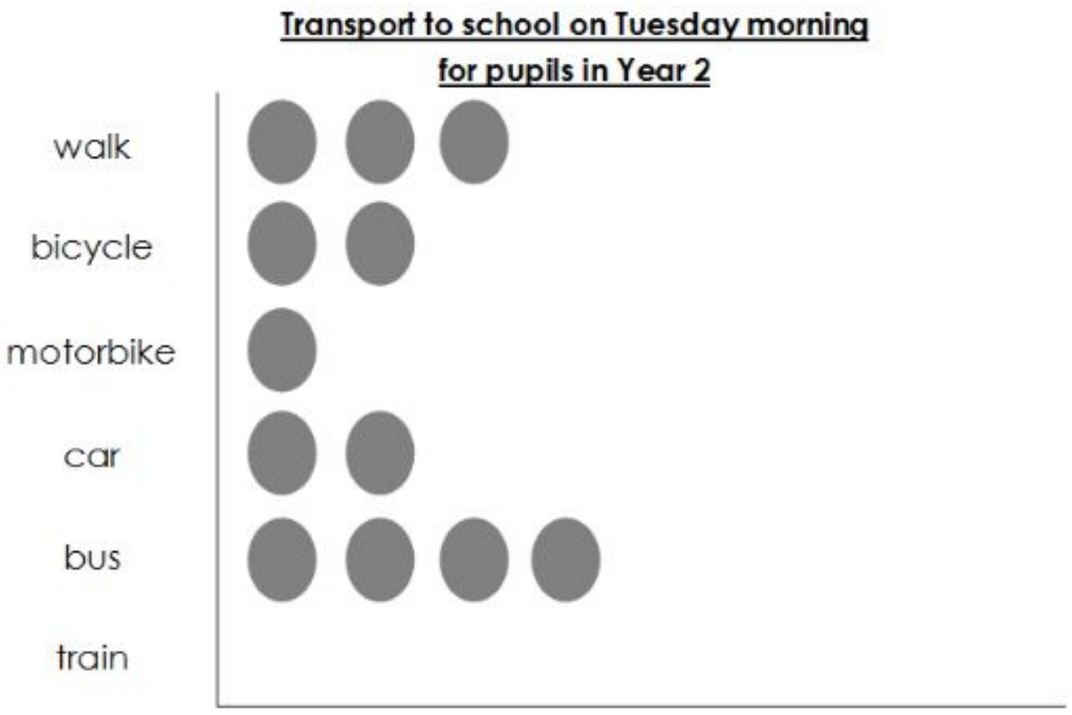

Each ● stands for 4 pupils.

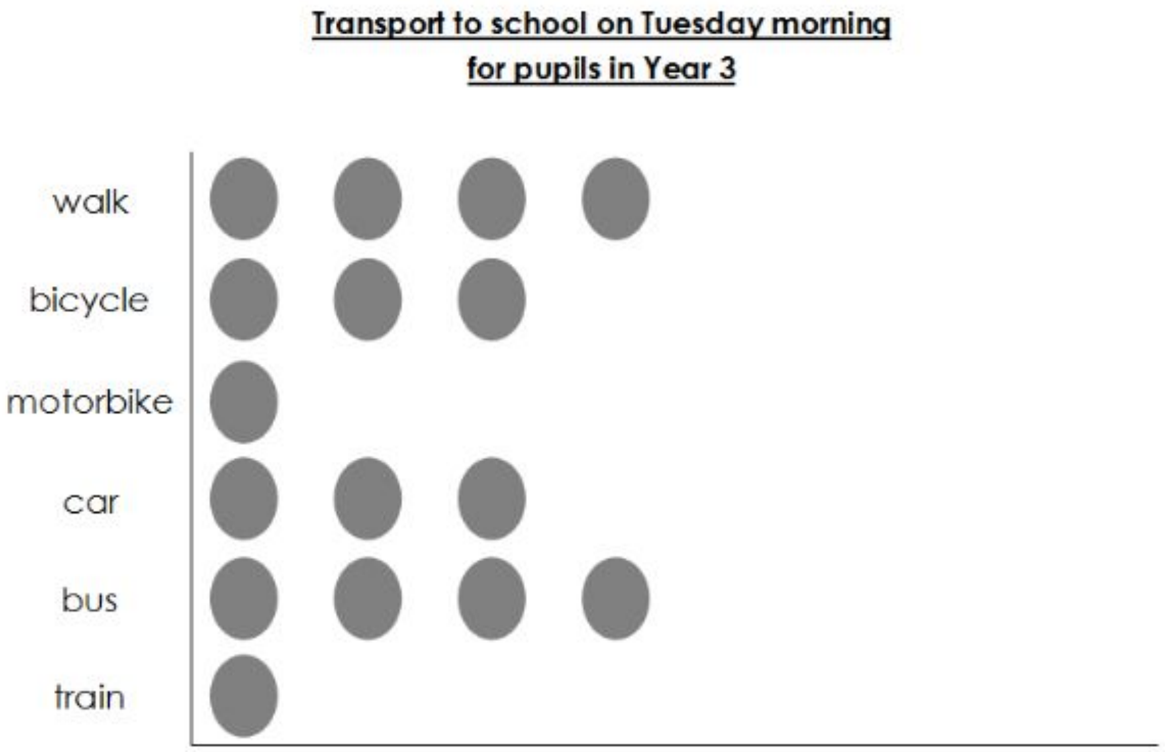

Each ● stands for 3 pupils.

Main task part B

Questions

1. How many pupils in total came by bus?
2. Did more pupils walk from year 2 or year 3?
3. How many pupils in year 2 took the train?
4. The same number of pupils from each year came by motorbike, true or false?
5. How many more went by bike in Year 3 than in Year 2?

Challenge -

2 children from year 2 got a taxi. How would you represent this?