Mathematics Independent Task

Money
Exploring different combinations of coins with a total of up to 20p

Mrs Khaira

Activity 1

1	2	3	4	5	6	7	8	9	10	11	12	13	14	15	16	17	18	19	20

Activity 2

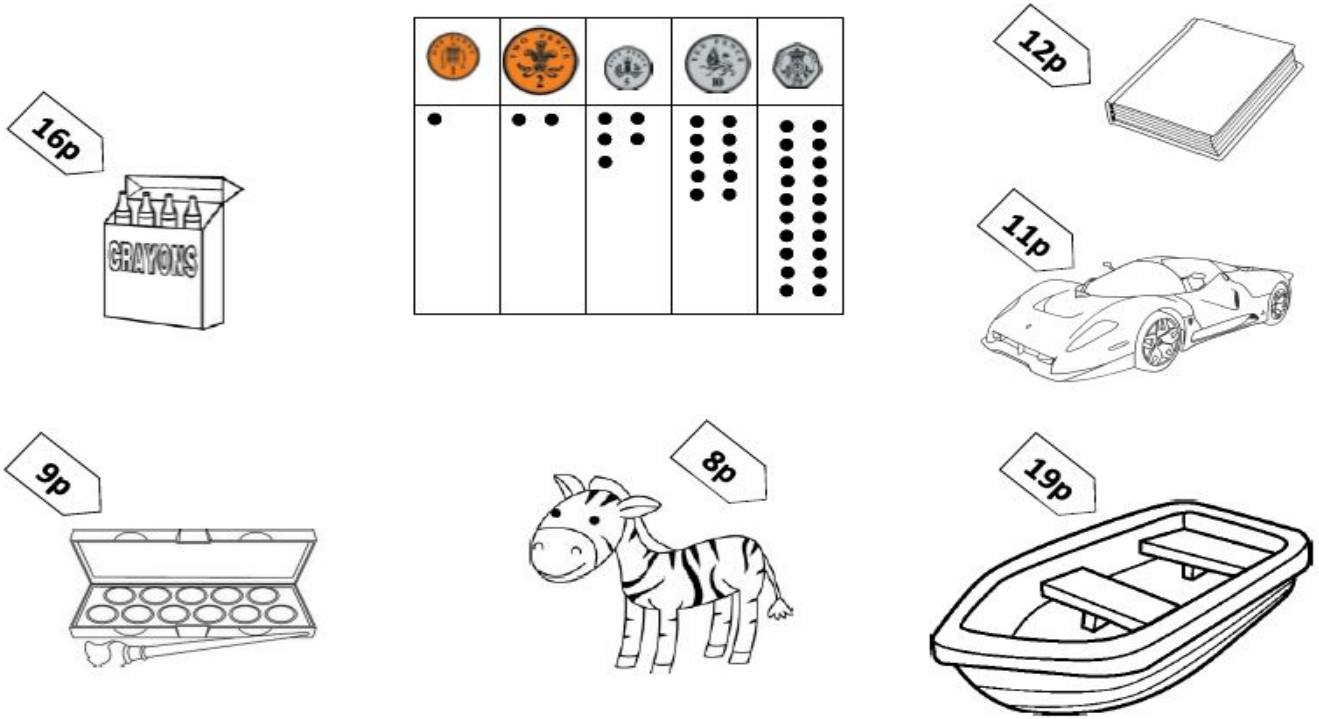

Activity 3

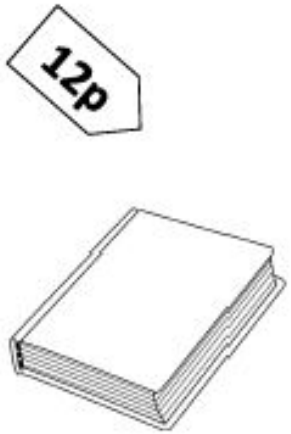

What **three** coins could you use to pay for the book?

Can you find all possibilities?

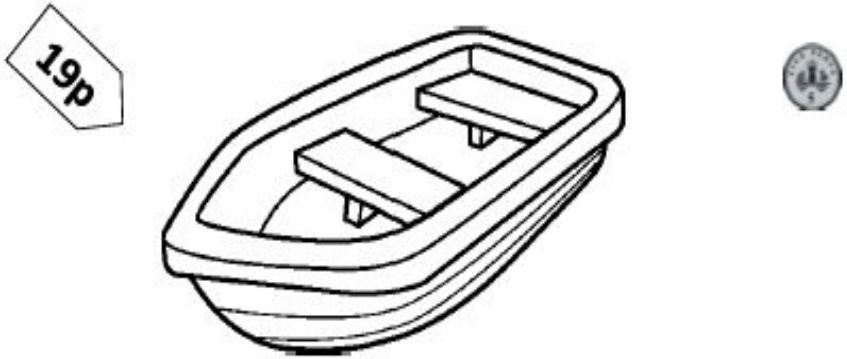

What coins could you use to pay for the boat if at least one of them is a 5p?

What is the least number of coins you could pay with?