Numeracy: Number - Building Understanding

Comparing groups of objects

Lesson 3 of 4

Helen

Which group has more dots?

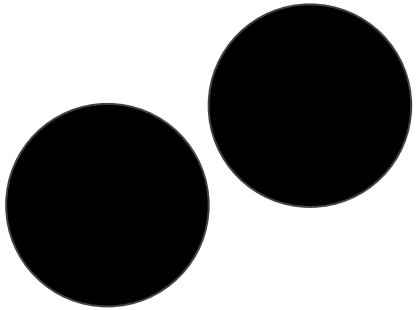

or

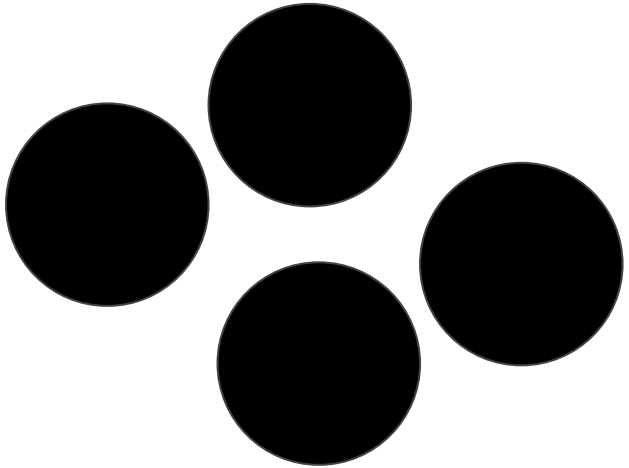

Which group has more dots?

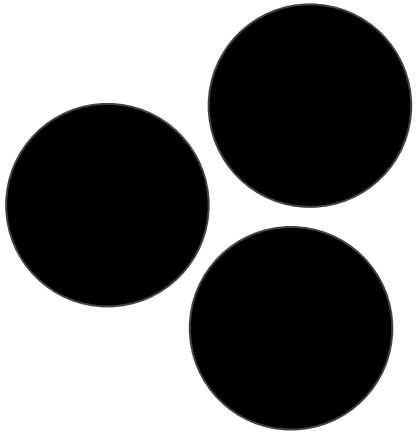

or

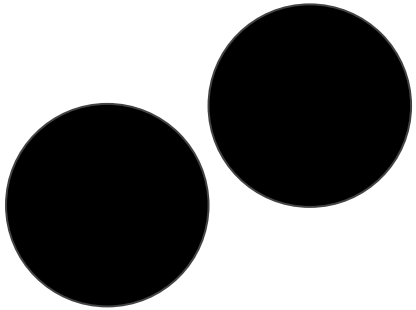

Which group has less dots?

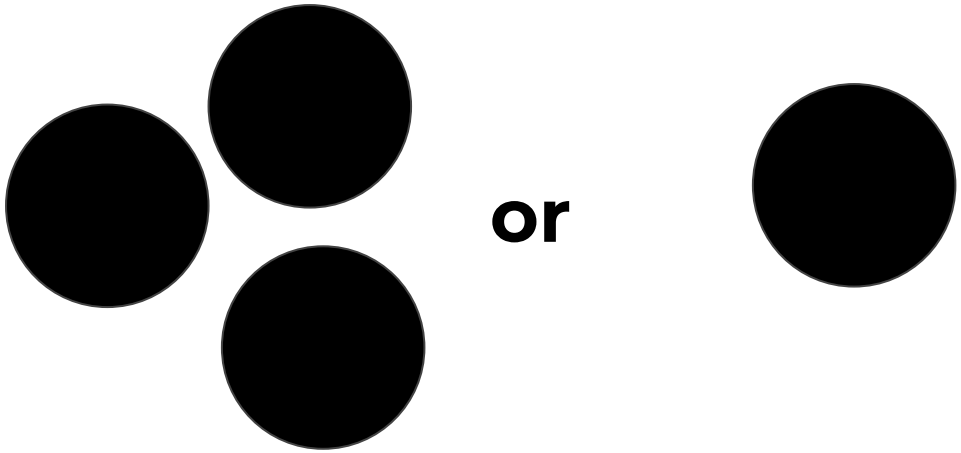

Which group has less dots?

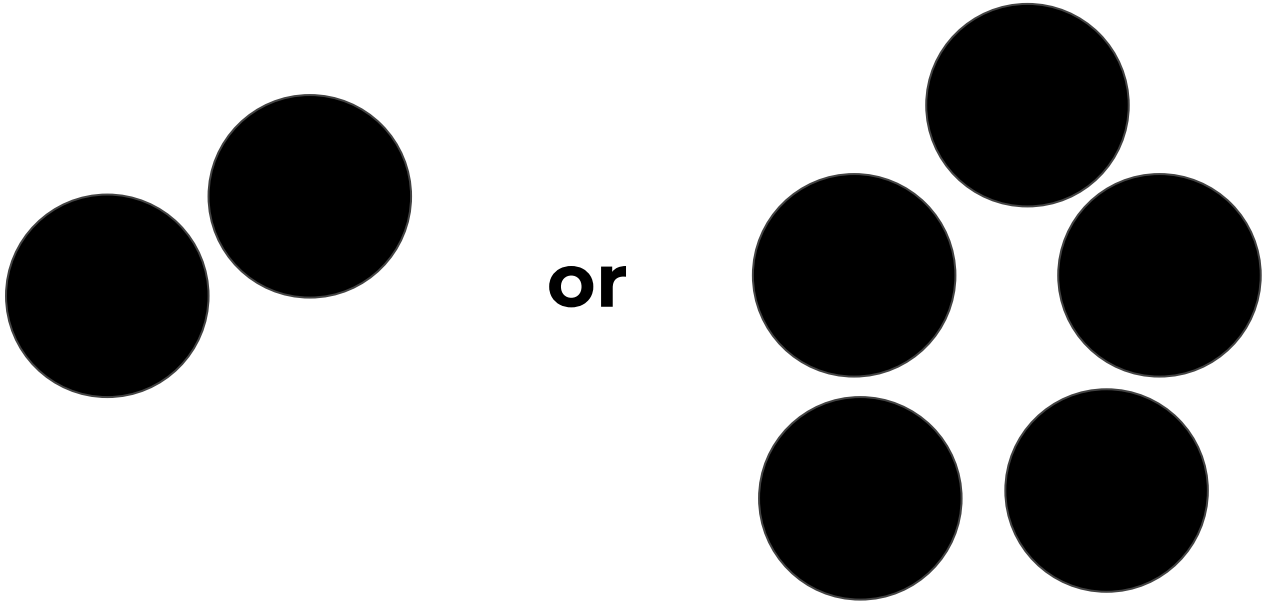