Mathematics

Time

Identifying quarter to on an analogue clock

Independent Task

Miss Sabzvari

Independent Task

- Draw the hands on the clocks for the times shown

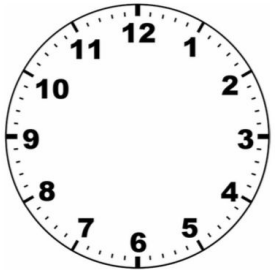

Quarter to three

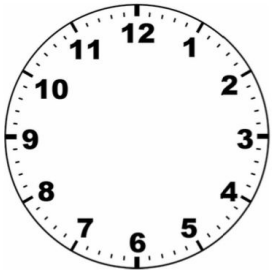

Quarter past three

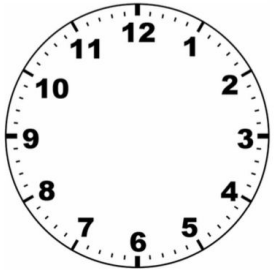

Quarter to four