Mathematics

Length and Perimeter
Measuring lengths to the nearest cm or nearest mm

Miss Hill

Independent Task

Draw a line with a length of 5 cm and 5 mm.

Start
from
this dot.

Draw a line that is 8 cm and 3 mm long.

Start
from
this dot.

Draw a line that is 10 cm and 7 mm.

Start
from
this dot.

Independent Task

4.

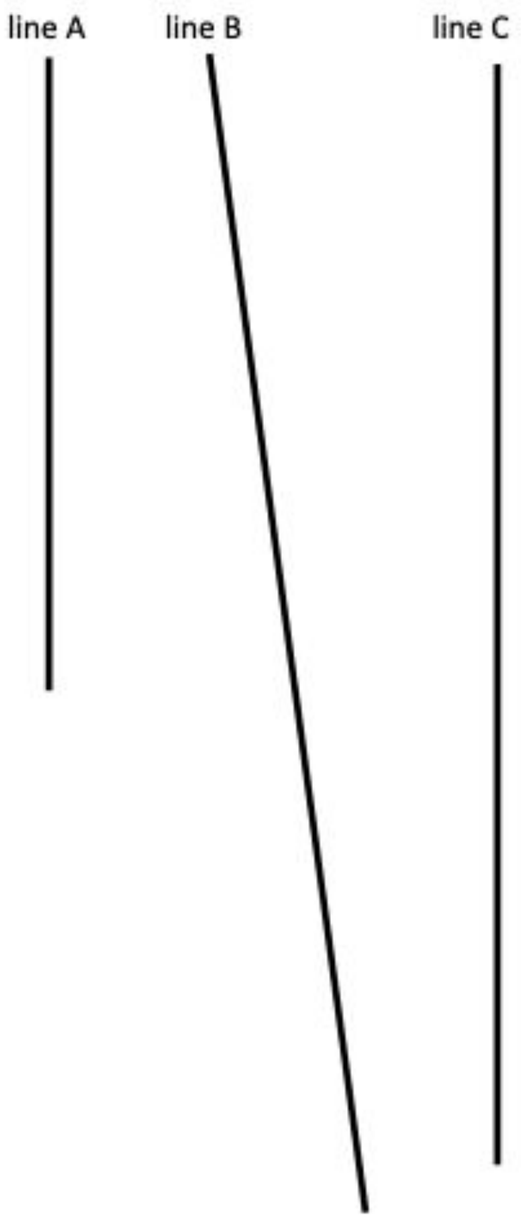

What is the length of line A in mixed units?

5. What is the length of line B in mixed units?

6. What is the length of line C in mixed units?