Recognise 3-D shapes Worksheet

Mathematics

Miss Parsons

Question 1

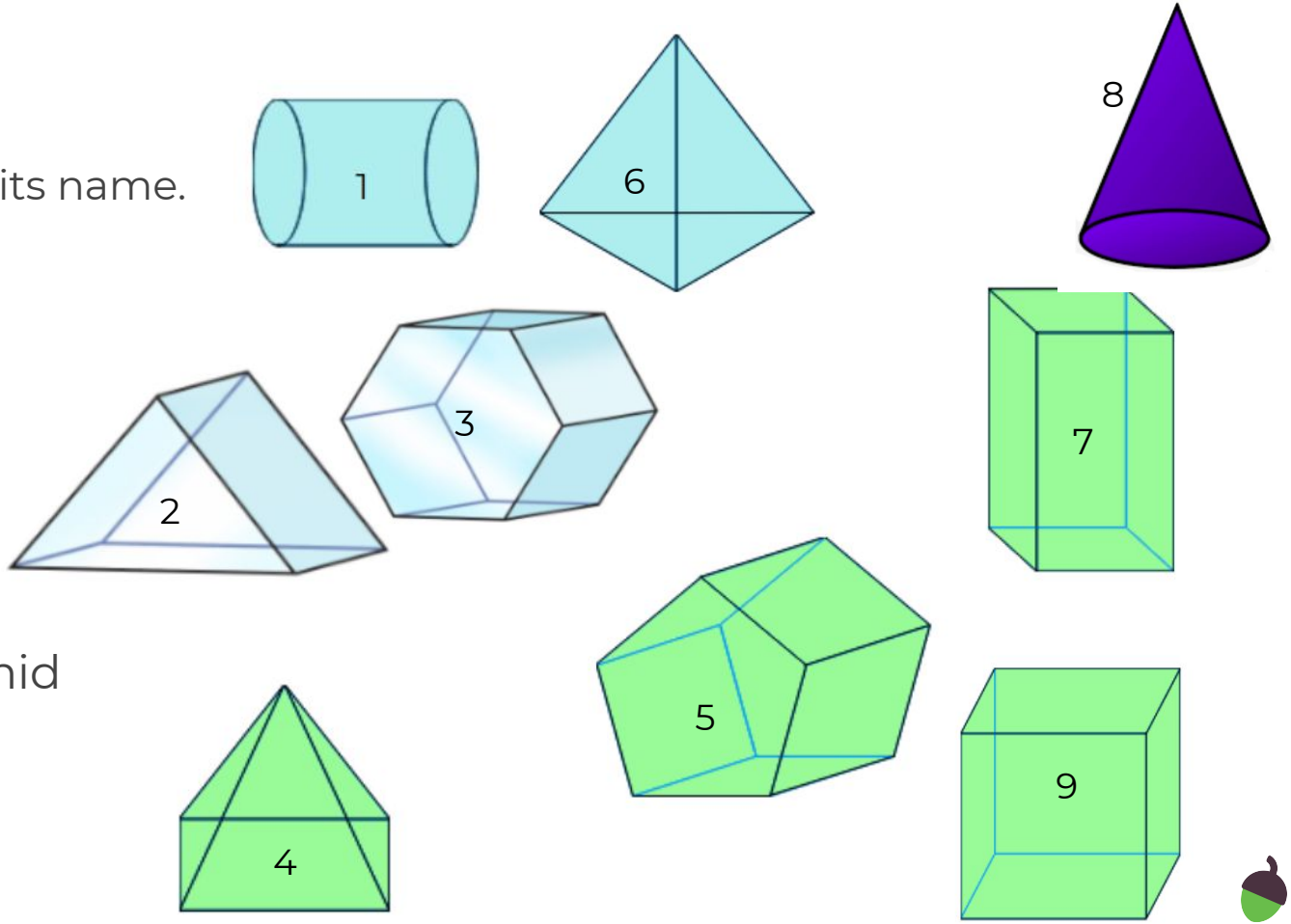

Match the shape to its name.

- cone
- cuboid
- hexagonal prism
- cylinder
- pentagonal prism
- cube
- tetrahedron
- square based pyramid
- triangular prism

Question 2

Complete the table of shape properties.

	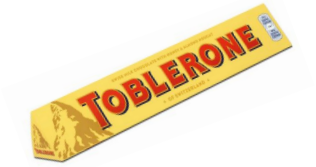	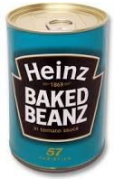	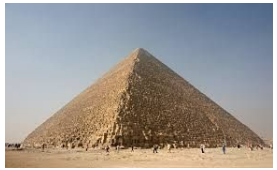	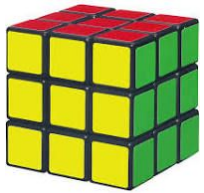
Name				
Vertices				
Edges				
Faces				

Question 3

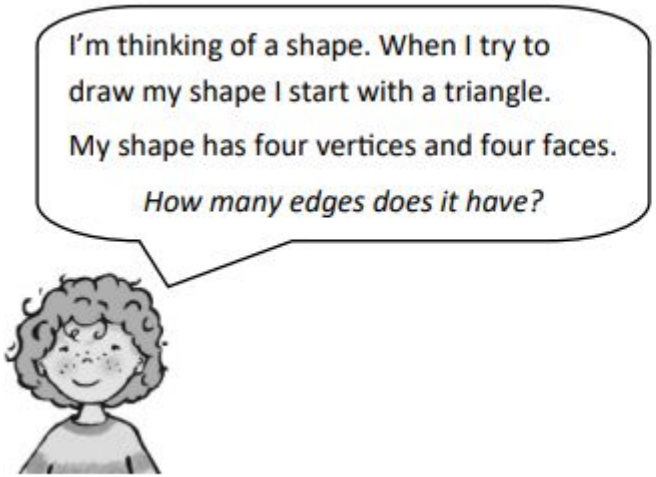

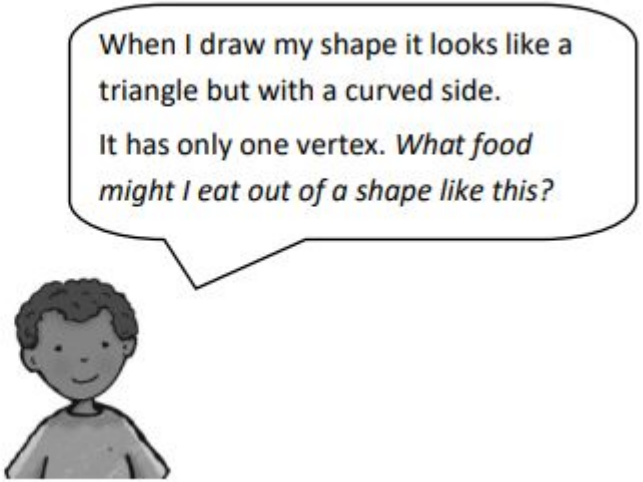

What shape is each person describing?
Write the name of the shape, sketch a diagram of the shape and answer their questions.

Question 4

Raeesa has drawn a 3-D shape.

His shape has 5 vertices, 8 edges and 5 faces.

What 3-D shape has Raeesa drawn?

Fran has drawn a 3-D shape.

Her shape has 5 faces, 9 edges and 6 vertices.

What 3-D shape has Fran drawn?

Question 5

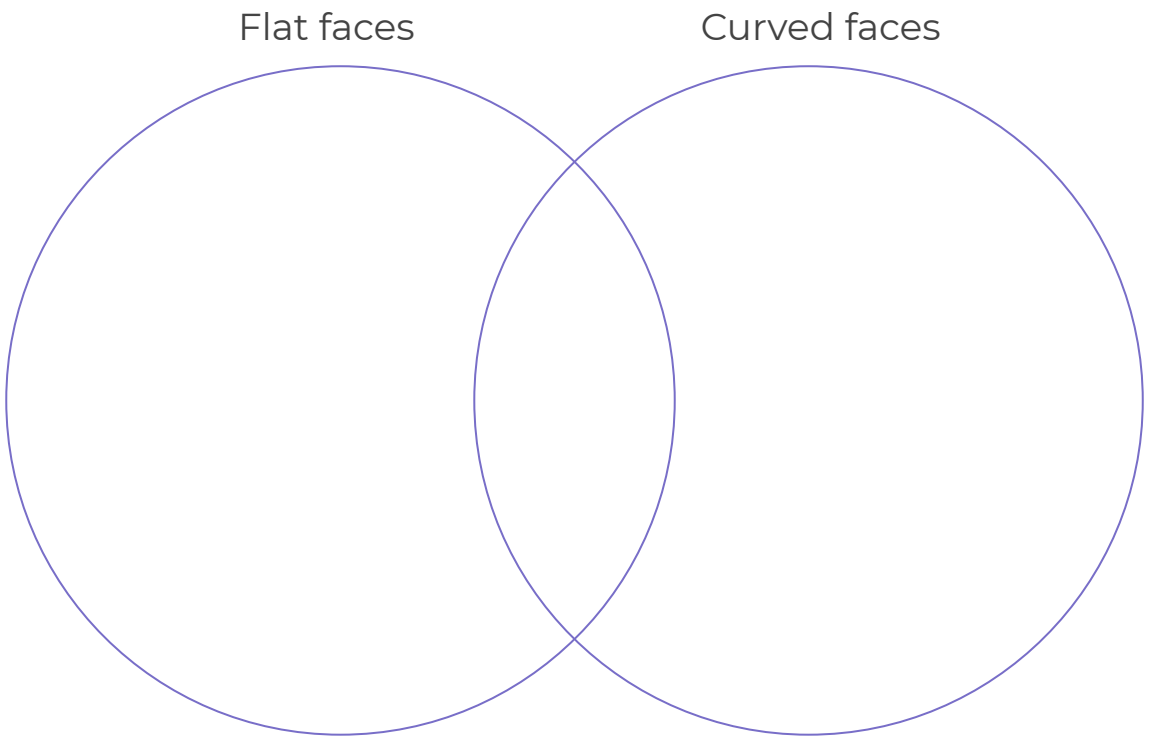

cuboid
sphere
cube
cylinder
cone
square based pyramid
triangular prism