Maths

Loci From a Line

Mr Bond

Loci from a line

1.

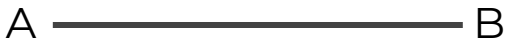

Draw the locus of points that are 3 cm from the line segment AB.

2.

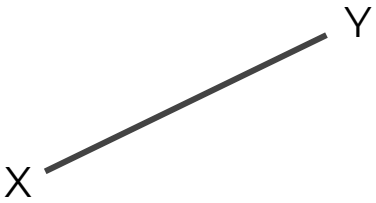

Draw the locus of points that are 4.5 cm from the line segment XY.

Loci from a line

3. Seb and Sana have both drawn the locus of point that are 2 cm from the line segment CD.

Who is correct? Explain your answer.

Seb

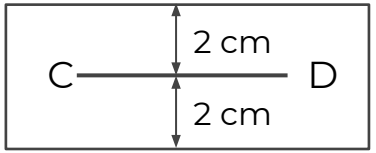

Sana

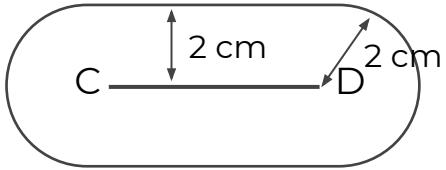

4.

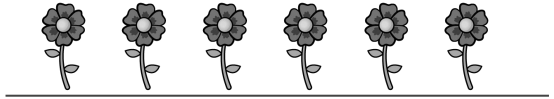

Simon wants to put a small fence exactly 1 metre around his flowers.

Using a scale of 1 cm = 0.25 metres, draw the locus of points where Simon should put his fence.

Answers

Loci from a line

1.

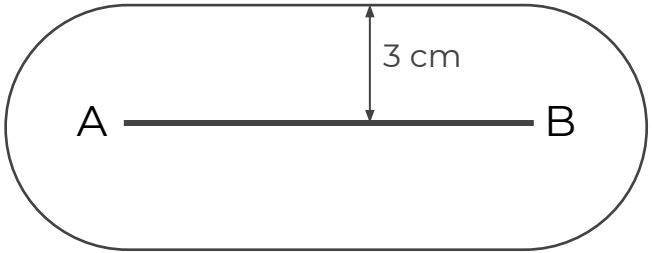

Draw the locus of points that are 3 cm from the line segment AB.

2.

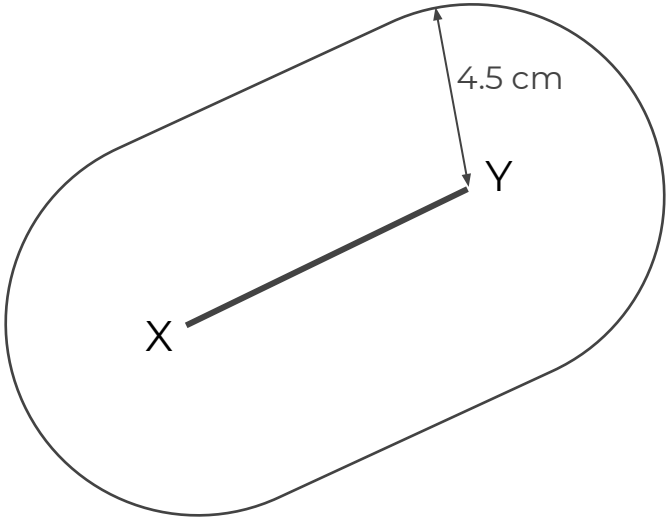

Draw the locus of points that are 4.5 cm from the line segment XY.

Loci from a line

3. Seb and Sana have both drawn the locus of point that are 2 cm from the line segment CD.

Who is correct? Explain your answer.

Seb

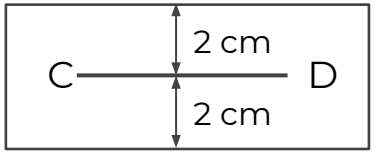

Sana

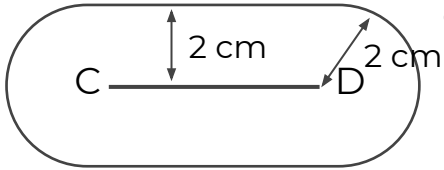

Sana is correct, Seb's will be more than 2 cm away from the line to the vertex of the rectangle

4.

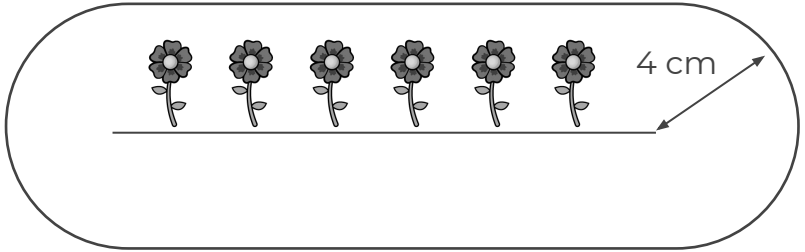

Simon wants to put a small fence exactly 1 metre around his flowers. Using a scale of 1 cm = 0.25 metres, draw the locus of points where Simon should put his fence.