Bar charts

Maths

Miss Davies

Bar charts

1. Harry recorded how often each of the members of his gym visited his gym last week in this frequency table. Draw a bar chart to represent this data.

Number of visits	Frequency
0	9
1	10
2	6
3	7
4	8
5	6
6	5
7	1

2.

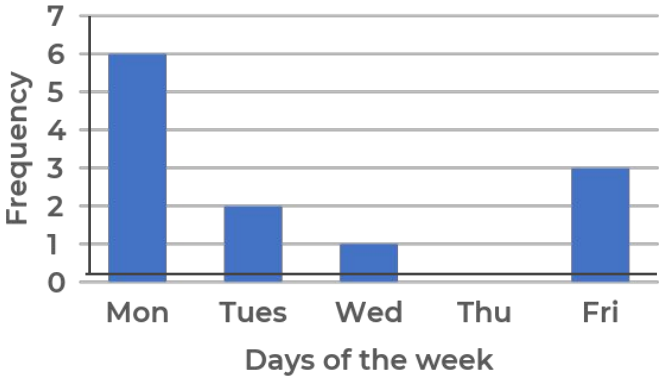

Claire recorded how many students were late to school in her class each day. This is a bar chart of her results.

a) What is the total number of lates?

b) What day is the mode?

c) Why do you think this is?

Answers

Bar charts

1.

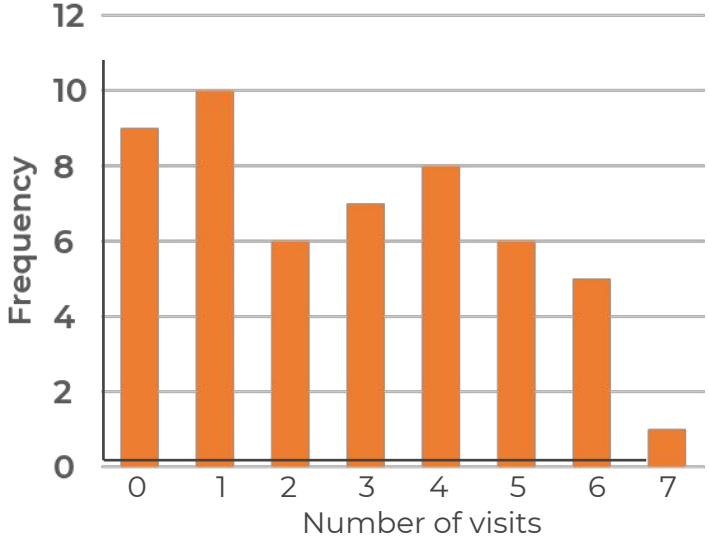

Harry recorded how often each of the members of his gym visited his gym last week in this frequency table. Draw a bar chart to represent this data.

2.

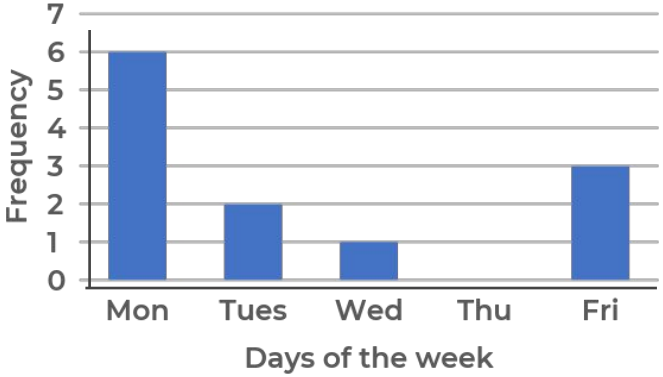

Claire recorded how many students were late to school in her class each day. This is a bar chart of her results.

a) What is the total number of lates? 12

b) What day is the mode? Monday

c) Why do you think this is?
Students do not sleep well on Sunday