Mathematics

Length and measurement application

Miss Hill

Independent Task

What unit of measurement would you use to measure these real life objects?
Millimetres, centimetres or metres?

Fingernail	Pencil	Rubber	Height of a Fridge

Independent Task

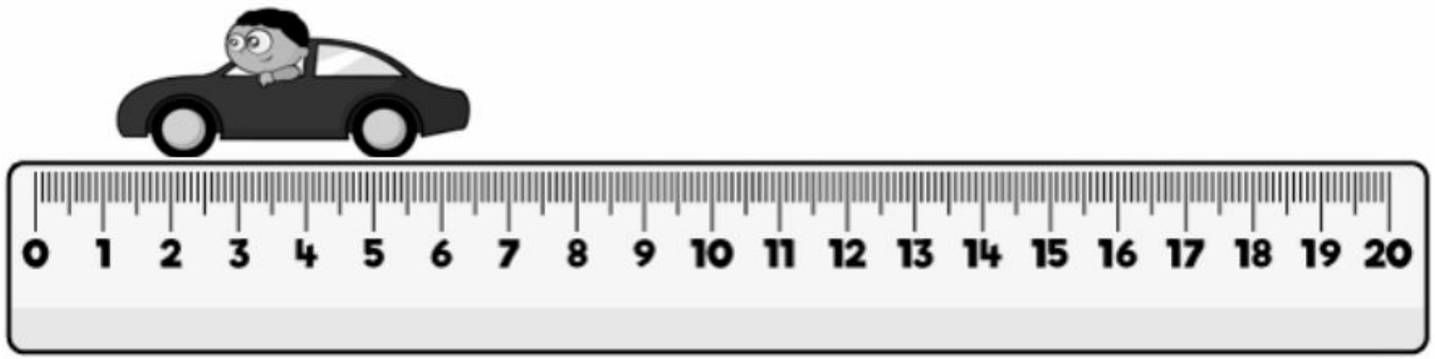

Three children measured the same toy car.
Eva says that the car is 6 cm and 5 mm

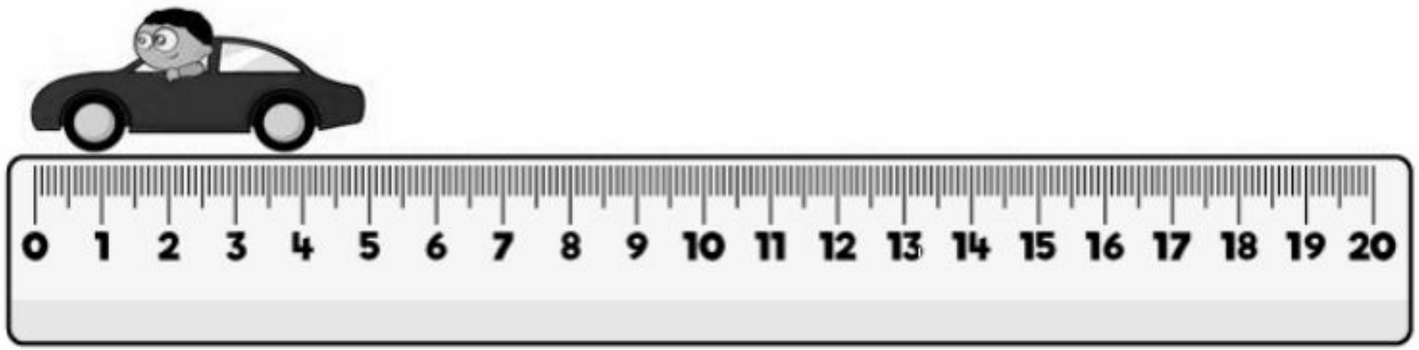

Dexter says the car is 5 cm

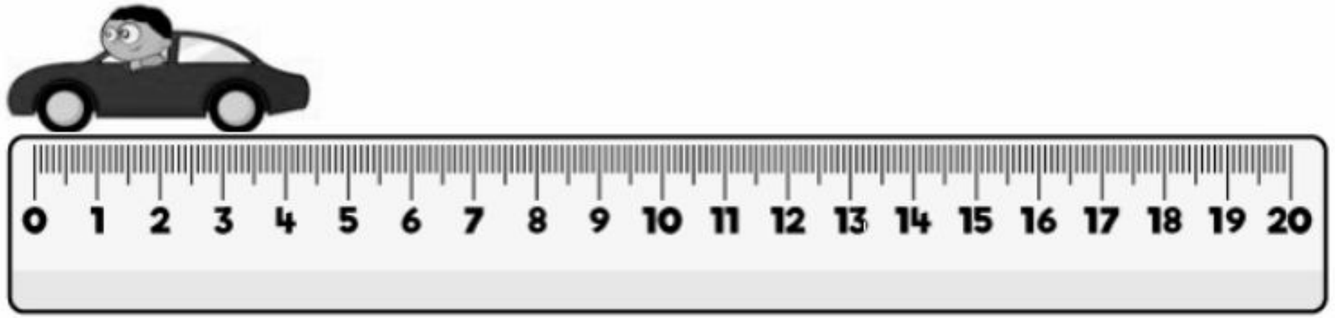

Annie says the car is 4 cm 5 mm
Who is correct? Who is incorrect? Explain why.

Source: White Rose Maths

Independent Task

Match the equivalent measurements

100 cm	20 mm
5m	500 cm
300 cm	1 m
2cm	3 metres

Independent Task

Four friends are growing sunflowers.
Lottie's flower is 10 cm and 3 mm tall.
Olly's flower is 100 mm tall.
Dayna's flower is 110 mm tall.
Annabel's flower is 10 cm 4 mm tall. Order the children's flowers in descending order.