What is a life cycle assessment? Worksheet

Science

Miss Couves

Natural materials

A material that comes from _____.

Synthetic materials

A material that is _____ .

Comparing coffee cups

Draw this table into your notes.

Type of cup	Reusable travel mug	Coated paper cup	Judgement
Raw materials			
Amount of material required			
Reusable?			
Biodegradable?			
Recyclable?			

Planning your evaluation

Copy and complete this table using your life cycle assessment.

Coated paper cups are better because…	Travel mugs are better because…
Overall I think that _____ is better because……	

Writing your evaluation

Use your planning sheet to write an evaluation in full sentences.