Short division Worksheet

Mr Ward

Warm up - Division patterns

Find the missing values

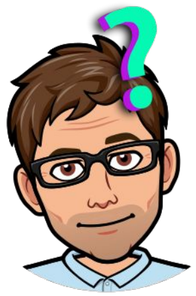

$24 \div ? = 4$

$? \div 4 = 6$

$? \div 6 = 40$

$240 \div ? = 60$

$240 \div ? = 4$

$? \div 40 = 6$

Talk Task - Short Division as sharing

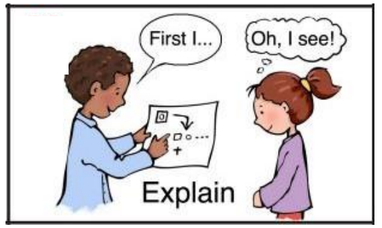

1. Complete the calculations using the short division method
2. If you have place value counters you can use these to demonstrate
3. Explain each step of the method including estimation
4. Try to use the key vocabulary learned today

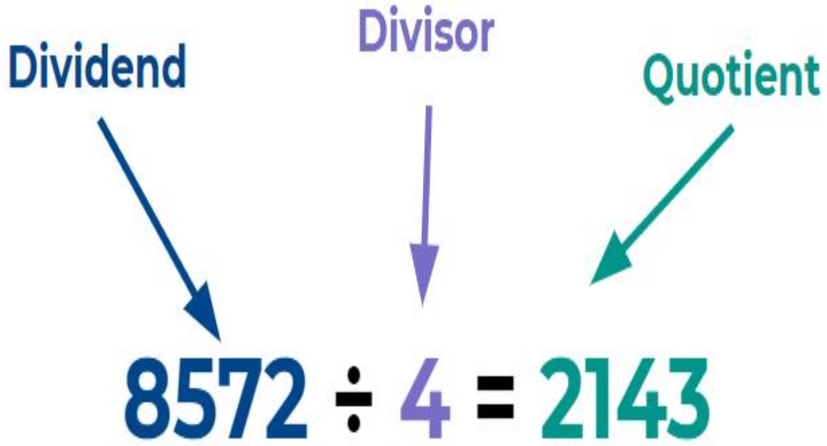

408 ÷ 3

1353 ÷ 3

948 ÷ 4

2536 ÷ 4

Independent Task - Short division

1. Create a maths story for a word problem for each calculation.
2. Estimate the answer first to check it is reasonable.
3. Calculate using the short division methods shown today.

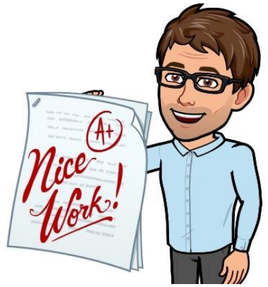

9477 ÷ 3 =

9378 ÷ 9 =

6870 ÷ 6 =

1694 ÷ 7 =

7305 ÷ 3 =

2527 ÷ 7 =

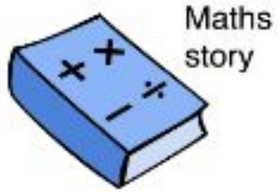

Dividend Divisor Quotient

256 ÷ 8 = 32

Independent Task - Short division Answers

1. Create a maths story for a word problem for each calculation.
2. Estimate the answer first to check it is reasonable.
3. Calculate using the short division methods shown today.

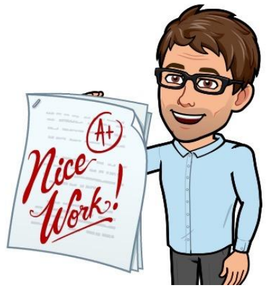

9477 ÷ 3 = 3159

9378 ÷ 9 = 1042

6870 ÷ 6 = 1145

1694 ÷ 7 = 242

7305 ÷ 3 = 2435

2527 ÷ 7 = 361

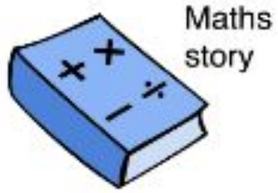

Dividend Divisor Quotient

256 ÷ 8 = 32