Mathematics

Writing equations to show comparison

Mrs Bramble and Miss Sidhu

Independent Task

Draw lines to show the partners. How many pupils don’t have a partner? Can you write an equation to show this?

1)

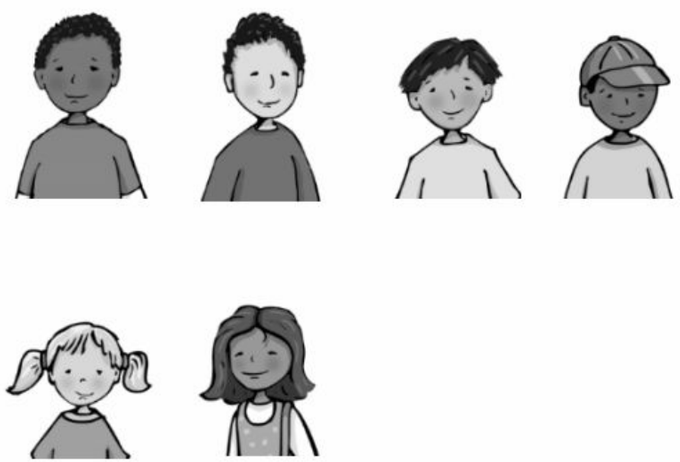

There are 4 boys and 2 girls.

$\square \quad - \quad \square \quad = \quad \square$

Independent Task

2)

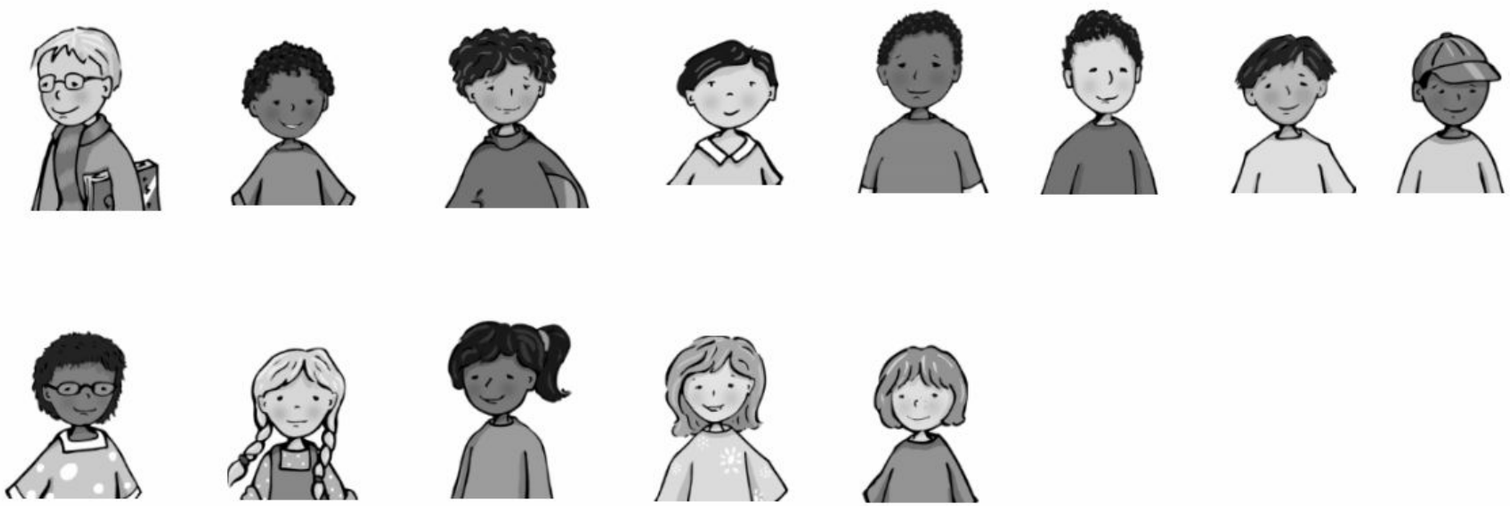

There are 5 girls and 8 boys.

□ - □ = □

Challenge

There are 11 boys and 15 girls.

Draw a picture to show the boys and girls:

□ - □ = □