Interpreting Line Graphs Worksheet

Mathematics

Mr Ward

Talk Task

Can you match the statements with the line graphs?

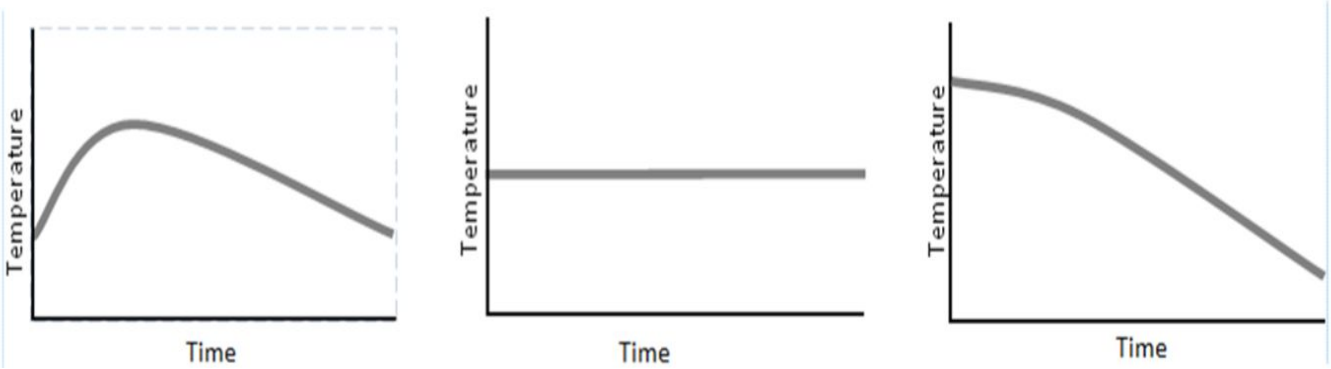

The temperature stayed the same all day

The temperature decreased across the day

The temperature increased and then decreased

In the morning the temperature decreased slowly

In the morning the temperature stayed the same

In the morning the temperature increased

In the afternoon the temperature decreased more quickly

In the afternoon the temperature stayed the same

In the afternoon the temperature decreased

Independent Task: Let’s have a go

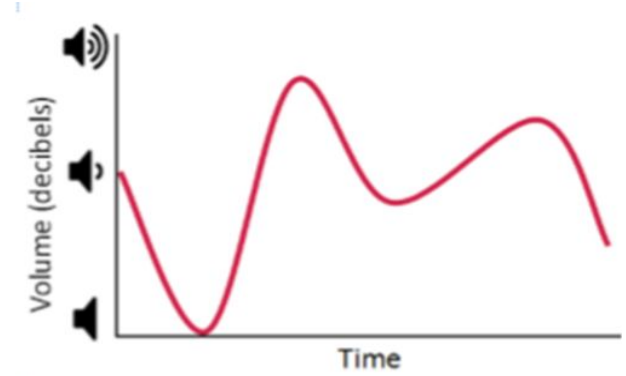

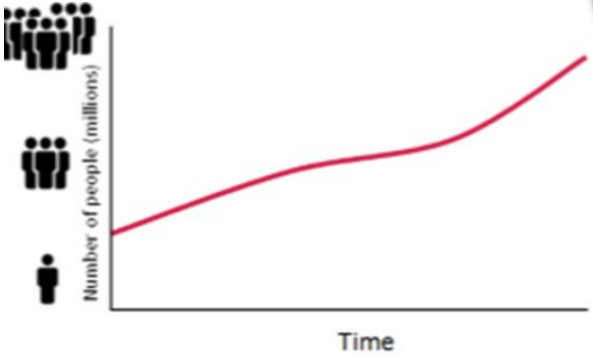

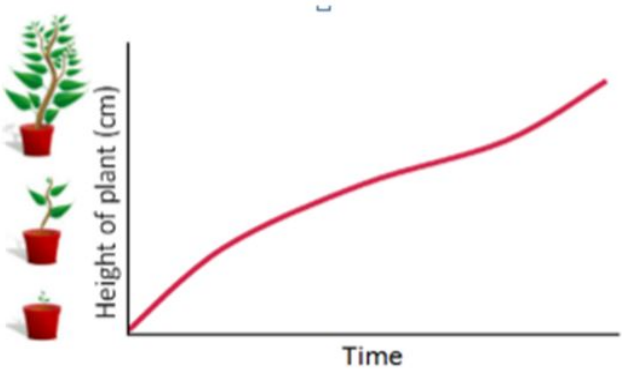

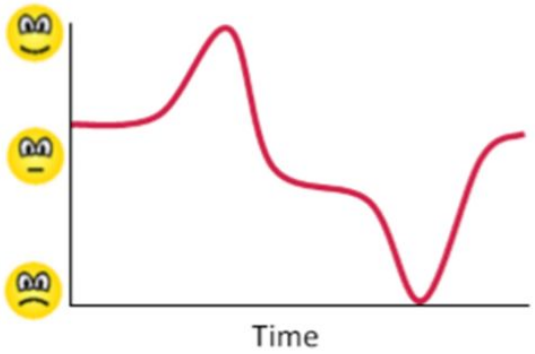

Look at the four different line graphs

What information is being presented?

Create a title and a suitable story for each graph.