Mathematics
Lesson 9 of 15

Unit 10: Measure and Money Problems
Money Bags

Independent Task

Mr Whitehead

Money Bags

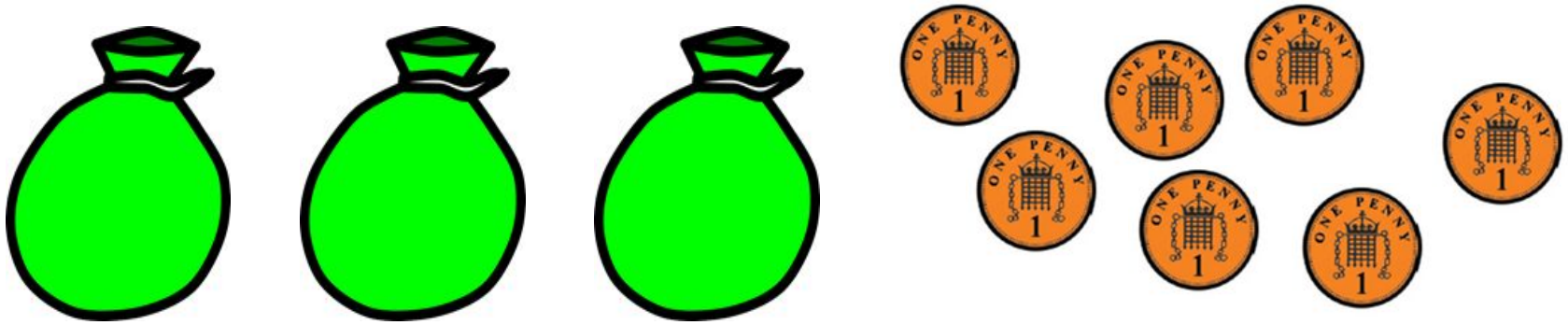

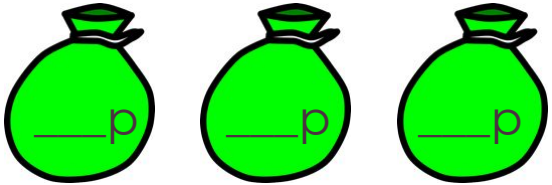

Louise had 7 pennies, which she divided between 3 bags. Could she then pay any sum of money from 1p to 7p without opening any of the bags?

Amounts that can be made using the bags:

_____

_

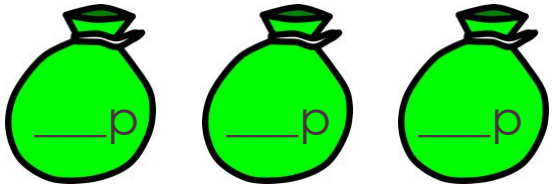

Amounts that can be made using the bags:

_____

_

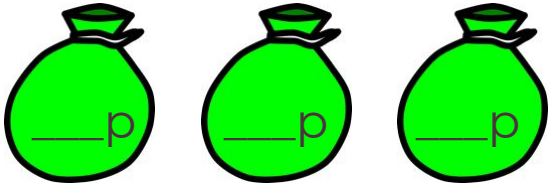

Amounts that can be made using the bags:

_____

_