# To find unit fractions of a given quantity Worksheet

Maths

Mr Latham

# Main Activity

## Activity

Find the fraction of a given quantity to solve the problems.

### True or False?

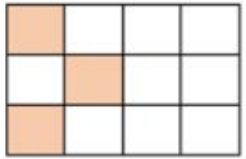

This shows $\frac{1}{4}$

Can you shade the same shape so that it shows $\frac{1}{3}$?

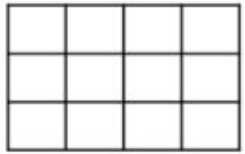

Who has more? Explain why.

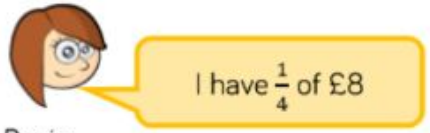


Rosie

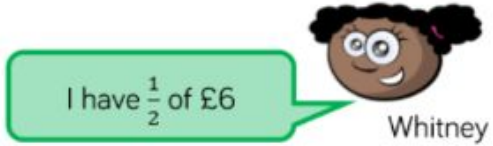


Whitney

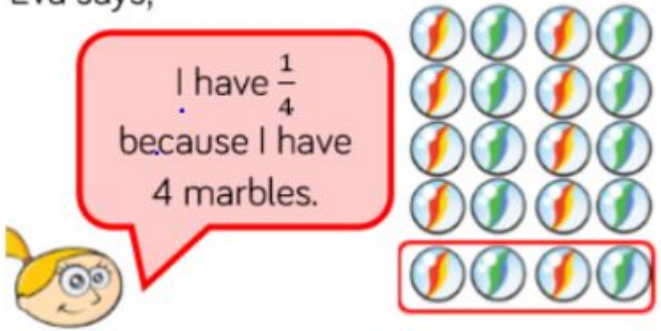

Eva says,

Do you agree? Explain why.