Mathematics

To find the mass of objects using non-standard units

Mrs Bramble and Miss Jones

Independent Task

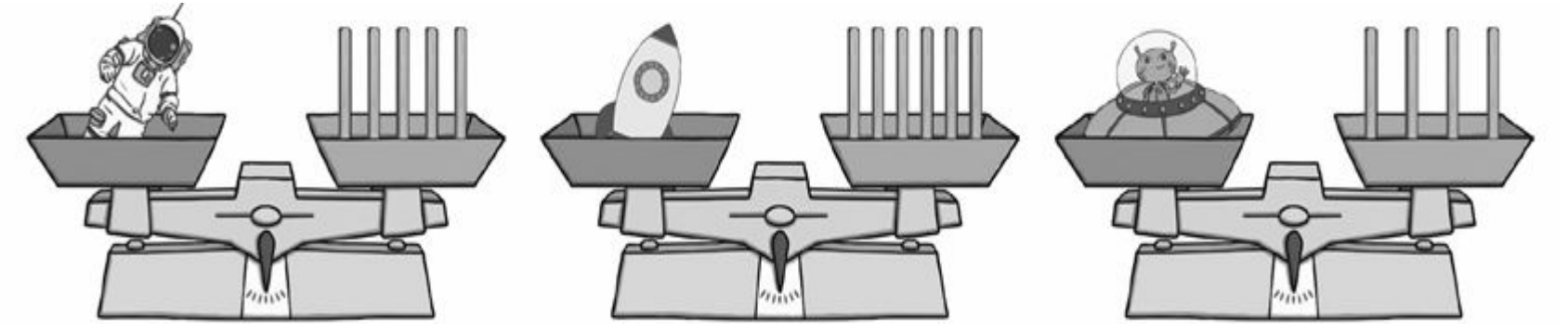

Match the scales
to the
correct statement.

It weighs more than 5 sticks.

It weighs less than 5 sticks.

It weighs the same as 5 sticks.

Independent Task

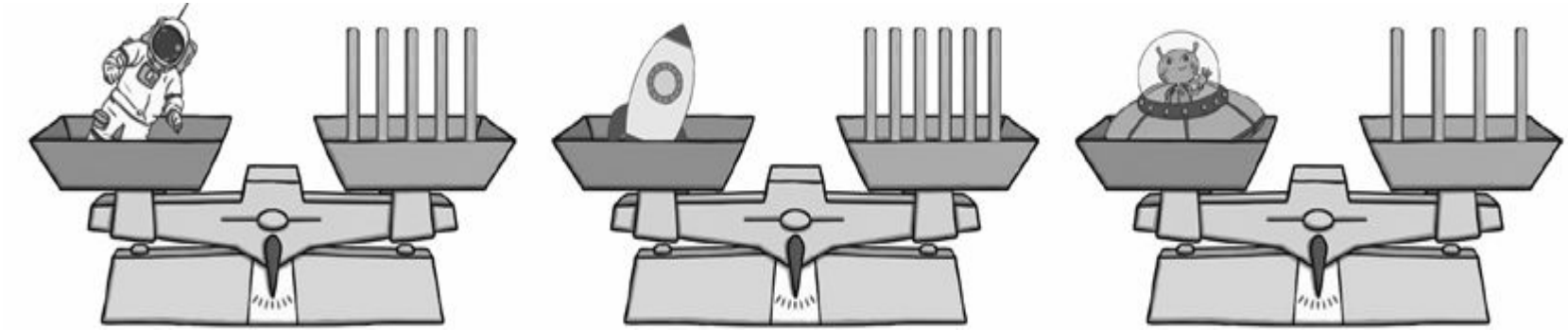

Use the words **more** or **less** to complete these sentences.

The rocket weighs _____ than the spaceman.

The alien weighs _____ than the rocket.

The spaceman weighs _____ than the alien.