Estimating and Rounding Contexts Worksheet

Mr Southall

1)

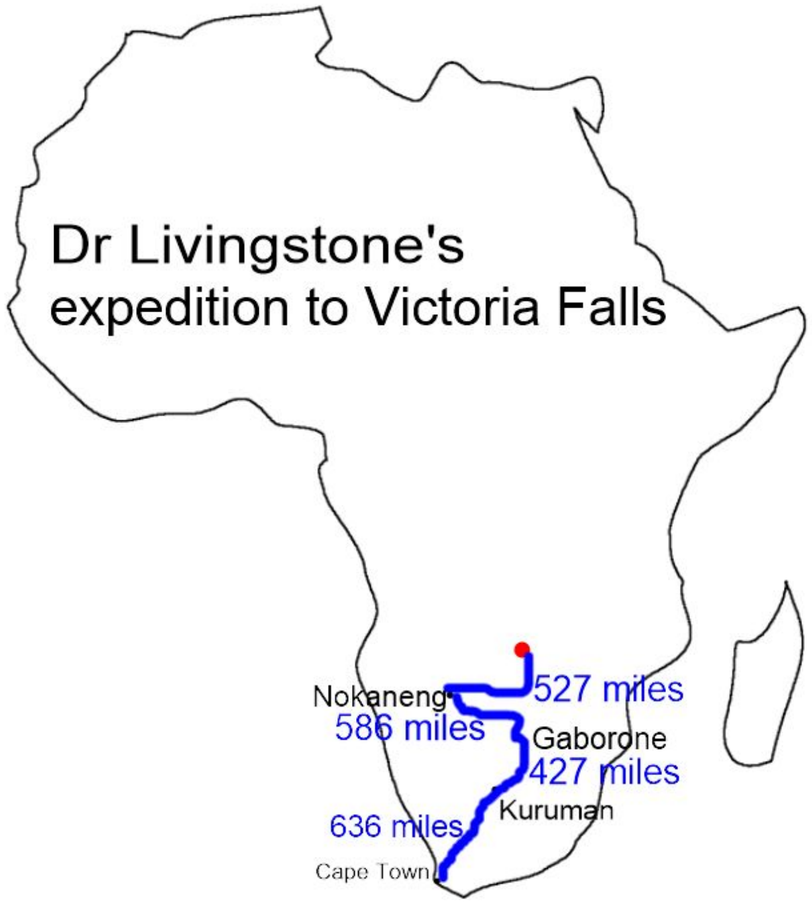

Which of these is a reasonable estimate for Dr Livingstone's expedition?

a) 2150 miles
b) 1500 miles
c) 2500 miles

1)

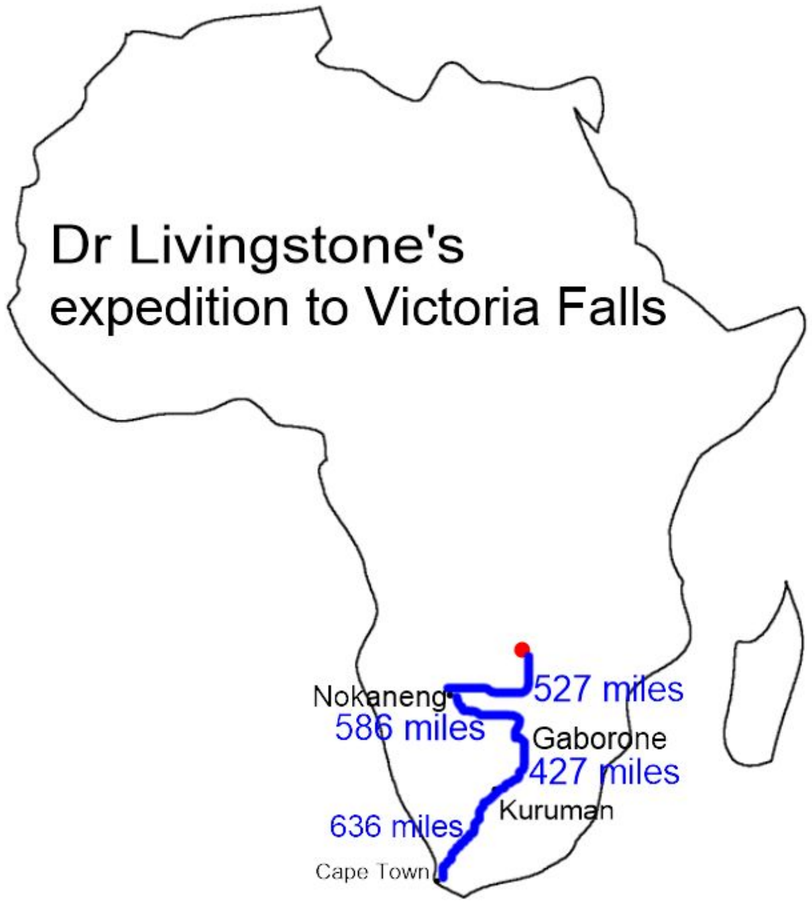

Which of these is a reasonable estimate for Dr Livingstone's expedition?

a) 2150 miles
b) 1500 miles
c) 2500 miles

2)

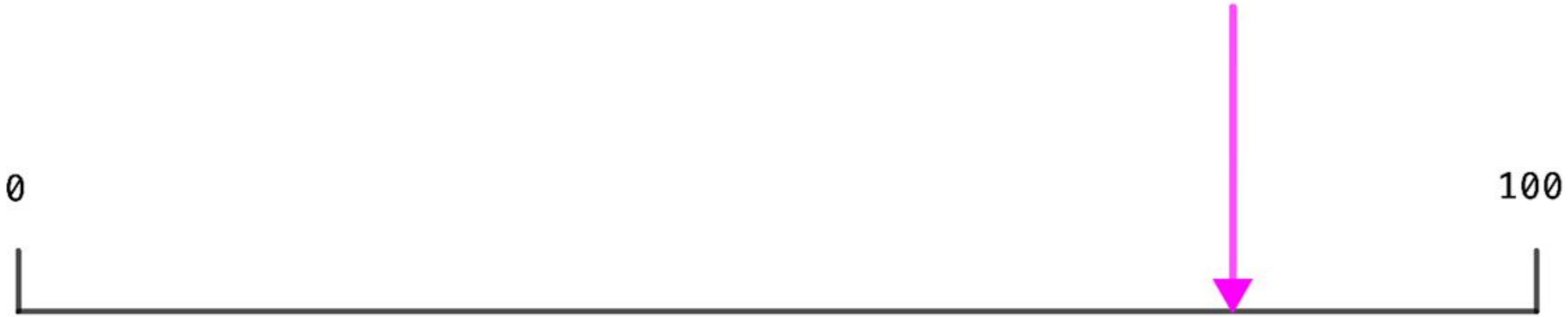

Estimate what the number is here on this scale:

3)

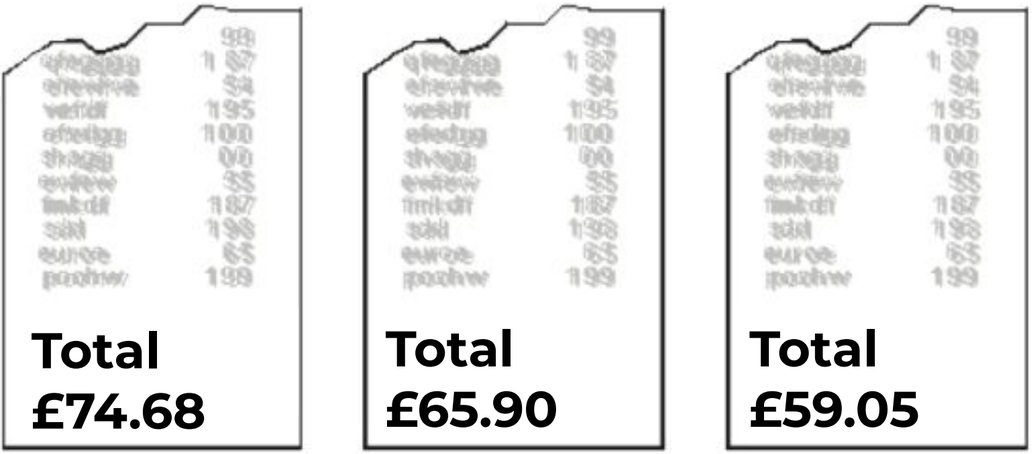

Estimate the total of these shopping receipts

4)

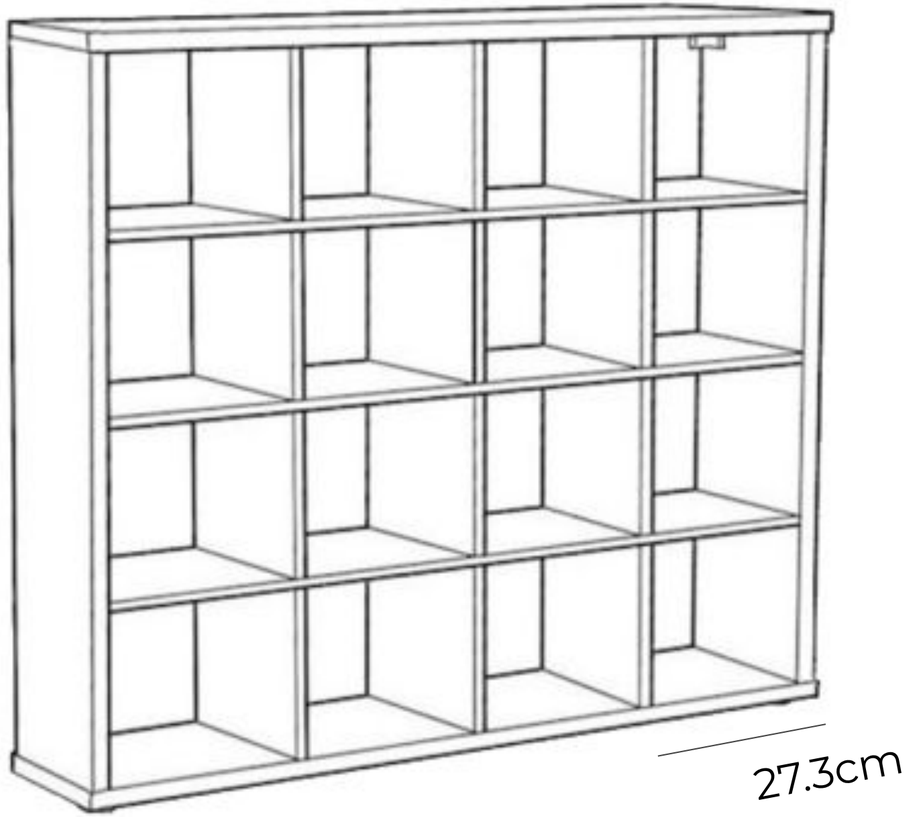

Graeme wanted to buy a shelving unit and needed to know if would fit his lounge. He only had a ruler instead of a tape measure so he measured the width of one square section. His measurement was 29.3cm. Sensibly estimate the height and width of the entire unit.

Independent Task

- Bethany and Ahmed each start with the same positive whole number (integer)
- Bethany then rounds her number to the nearest ten and adds it to Ahmed's number to get 58
- What is Ahmed's number?