Mathematics

Place Value Application Lesson

Miss Hill

Independent Task

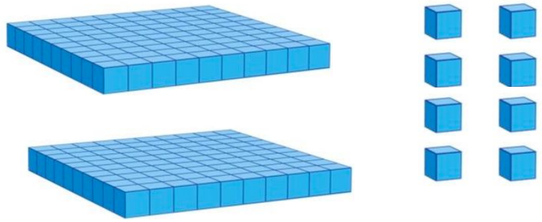

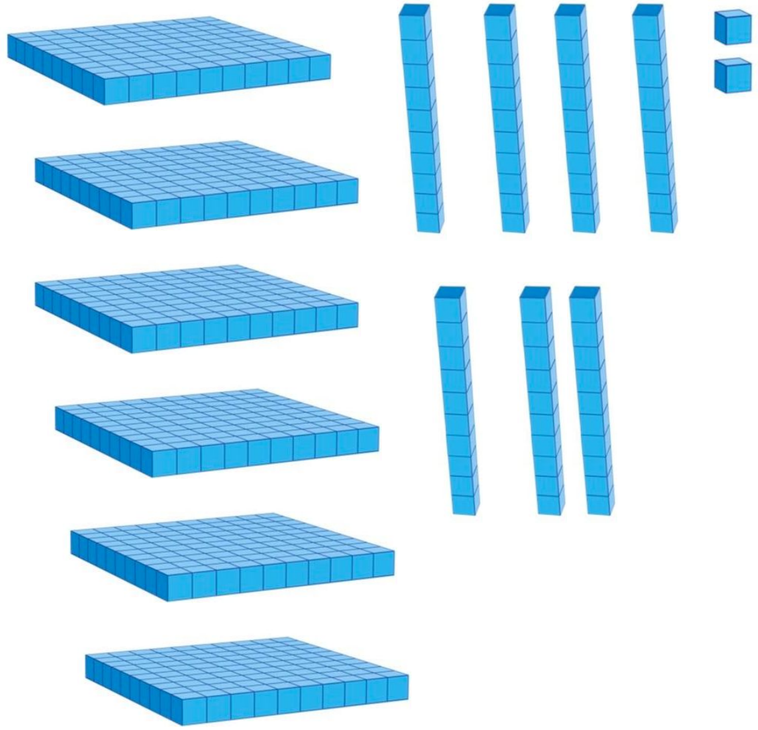

What number is represented in each set?

Independent Task

Olly has made a 3-digit number with these cards.

3	5	8

What other 3-digit numbers can he make with these cards? What is the biggest number he could make?

Independent Task

8 hundreds, 3 tens and 6 ones together make _____

457 is made of _____ hundreds, _____ tens and _____ ones.

250 is made of _____ hundreds and _____ tens.

Independent Task

Find the value of ■ in each of these statements:

■ = 500 + 70 + 4

628 = ■ + 20 + 8

703 = 700 + ■ + 3

Independent Task

674 is made of 6 hundreds, 7 tens and 4 ones.
674 is also made of 67 tens and 4 ones.
674 is also made of 6 hundreds and 74 ones.

Find different ways of expressing:

- 630

- 704