Mathematics

Lesson 4 of 10

Numbers within 10:
Counting up to nine objects reliably

Miss. Molnar

Can you represent the number and match it to the picture?

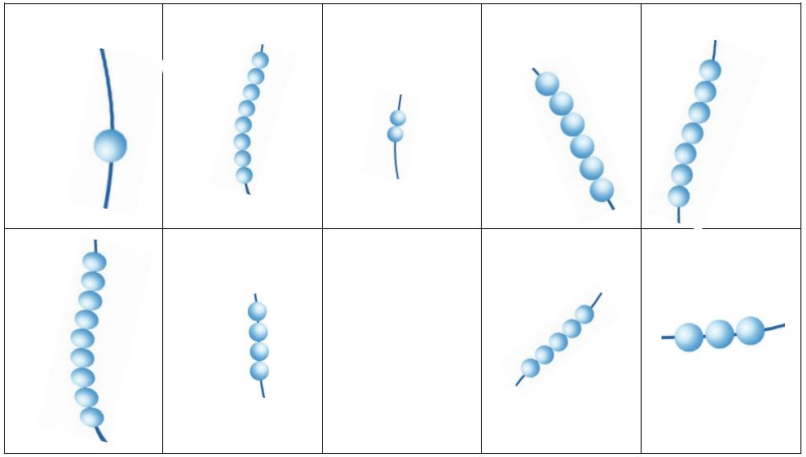

1	2	3	4	5
6	7	8	9	

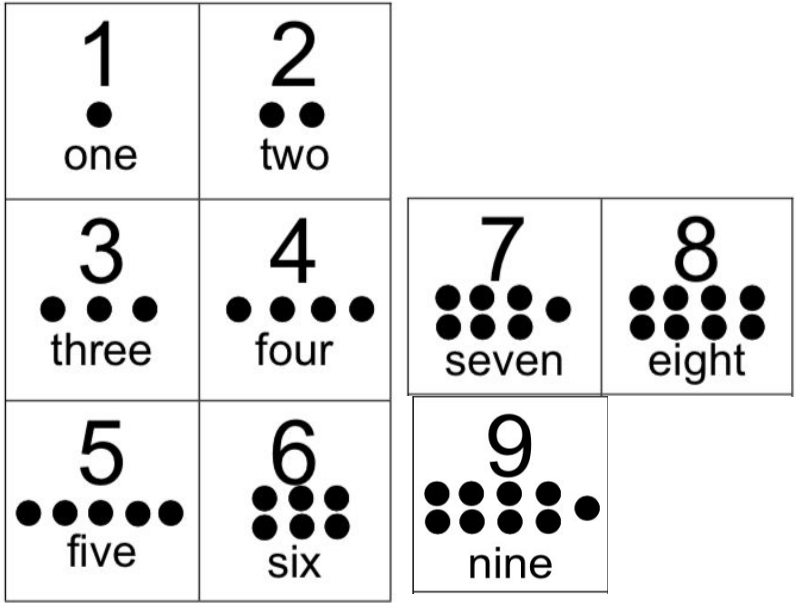

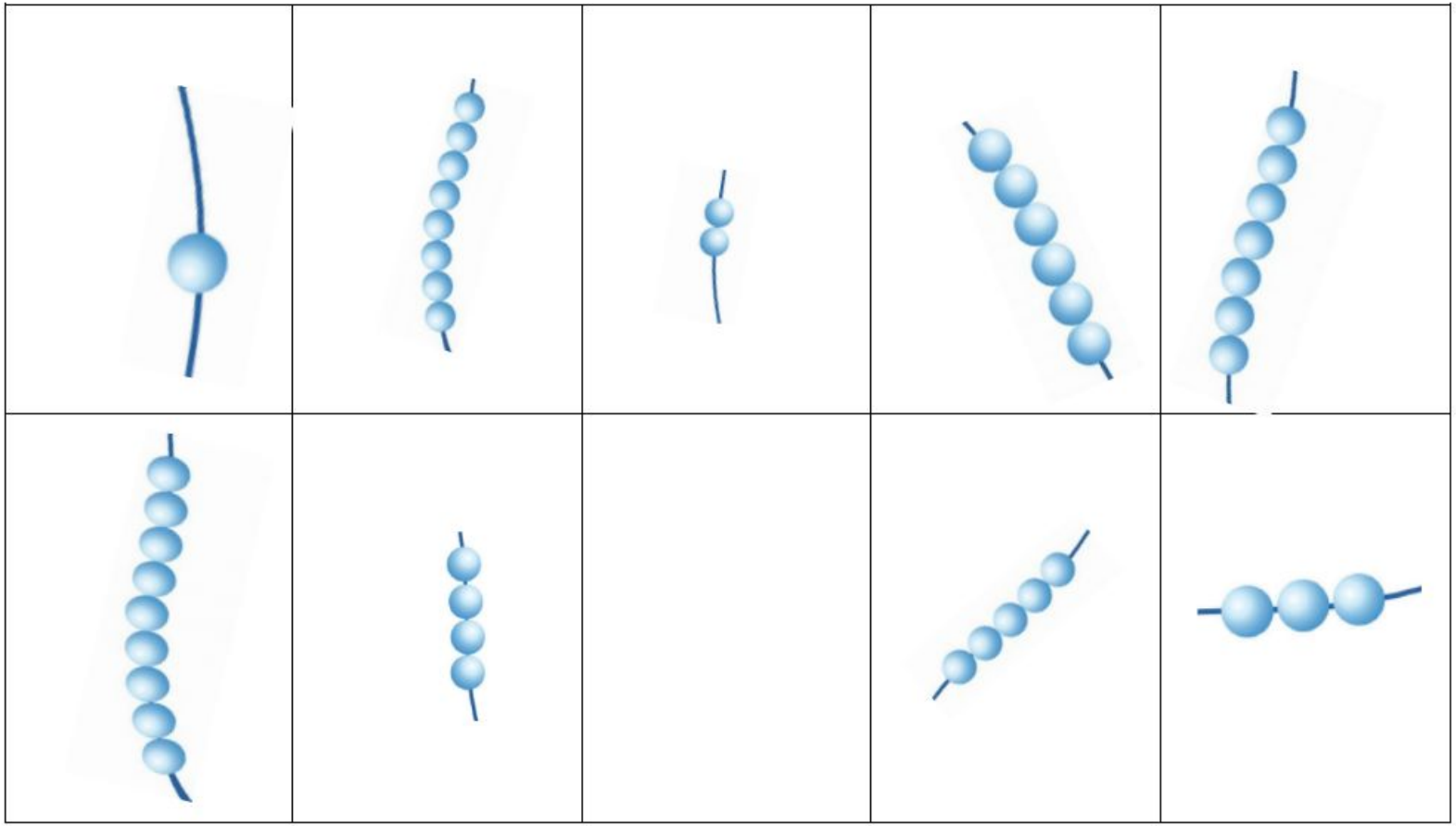

1 one	2 two
3 three	4 four
5 five	6 six
7 seven	8 eight
	9 nine

1	2	3	4	5	6	7	8	9