Maths

To compare numbers within 100 using a number line.

Mrs Bramble & Miss Sidhu

Independent Task

Task

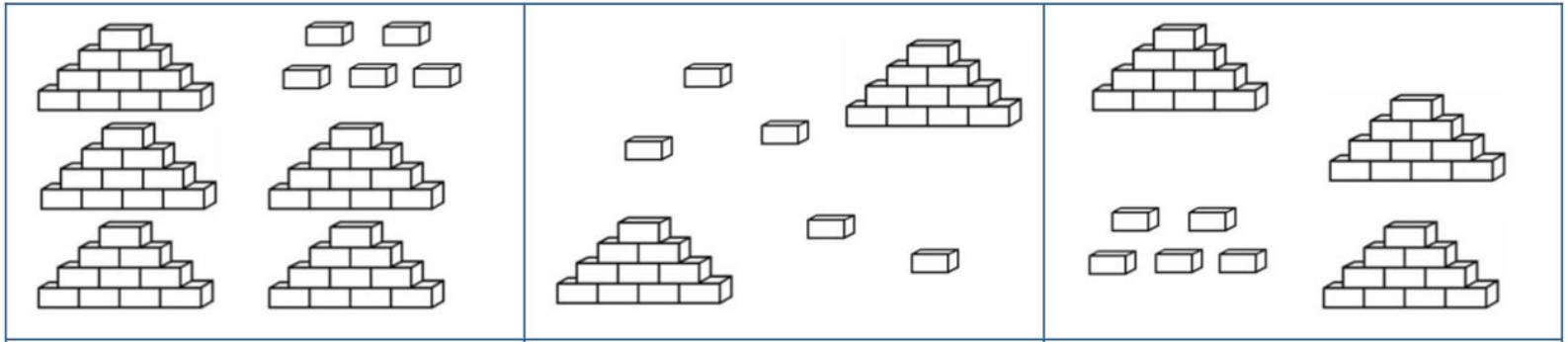

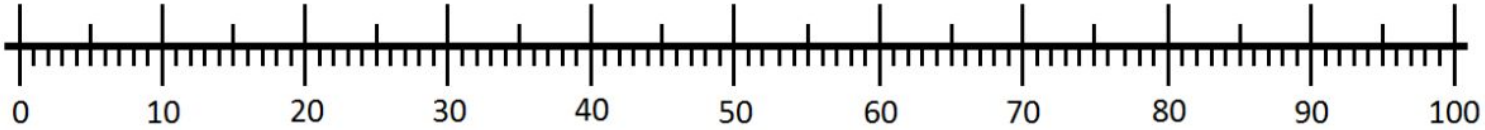

Alan has ____ bricks.	Bert has ____ bricks.	Charlie has ____ bricks.

Who has the most bricks? _____

Who has the fewest bricks? _____

Independent Task

Task

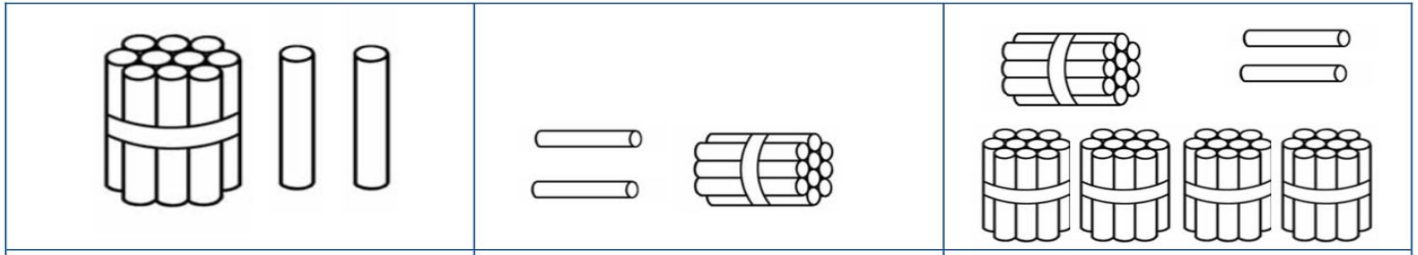

Daniel has ____ sticks.	Eleni has ____ sticks.	Faris has ____ sticks.

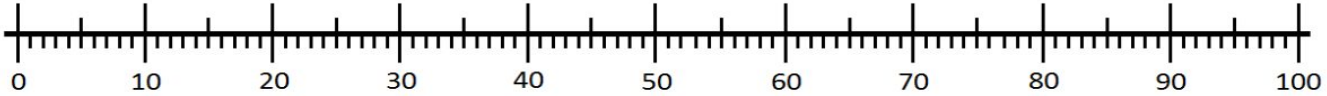

Tick the **true** statements.

Eleni has fewer sticks than anyone else. ☐

Faris has the most sticks. ☐

Daniel has an equal number of sticks to Eleni. ☐

☐

Answers

Task

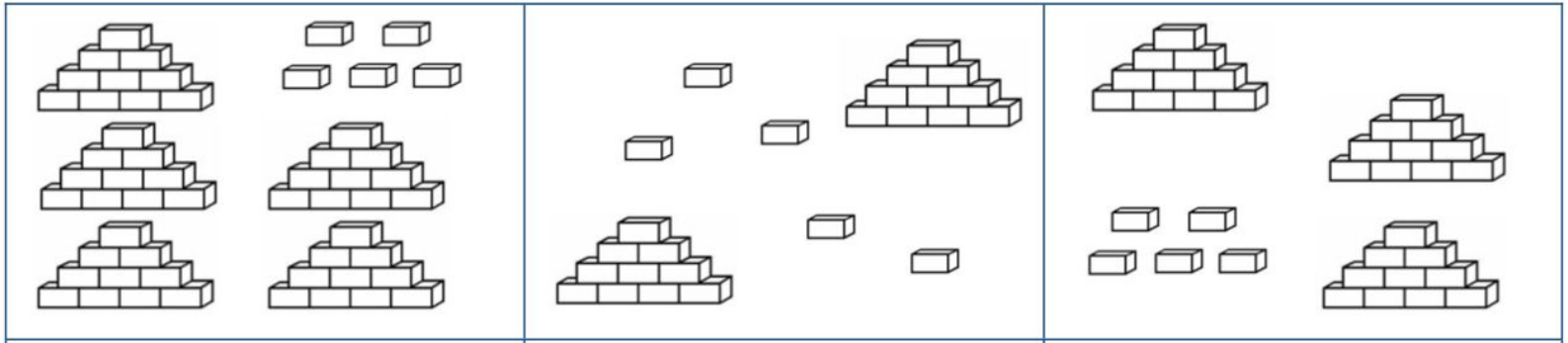

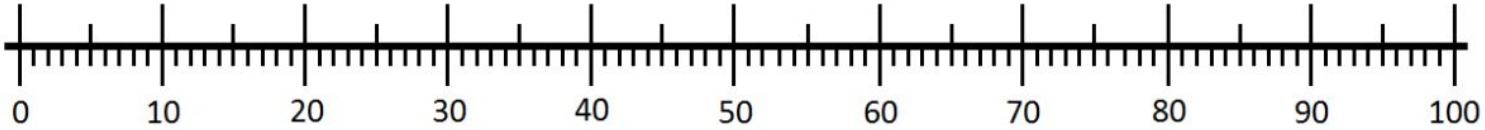

Alan has 55 bricks.	Bert has 25 bricks.	Charlie has 35 bricks.

Who has the most bricks? Alan has the most bricks.

Who has the fewest bricks? Bert has the fewest bricks.

Answers

Task

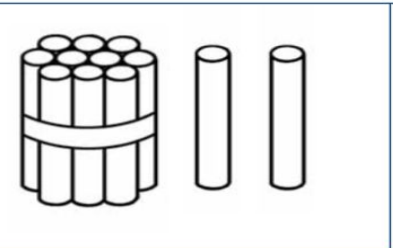	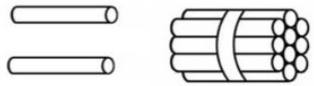	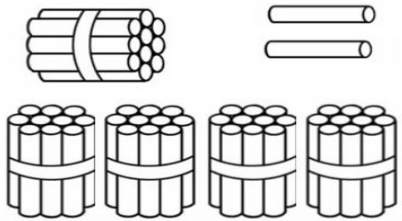
Daniel has 12 sticks.	Eleni has 12 sticks.	Faris has 52 sticks.

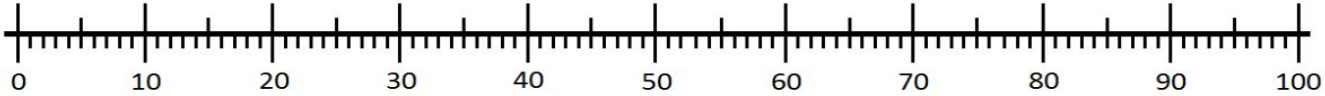

Tick the **true** statements.

- [ ] Eleni has fewer sticks than anyone else.
- [x] Faris has the most sticks.
- [x] Daniel has an equal number of sticks to Eleni.
- [ ]