Mathematics

Practising finding one more and one fewer and ten more and ten fewer

Miss Hughes

Independent Learning

Which number is one more?
Which number is one fewer?
Which number is ten more?
Which number is ten fewer?

1.

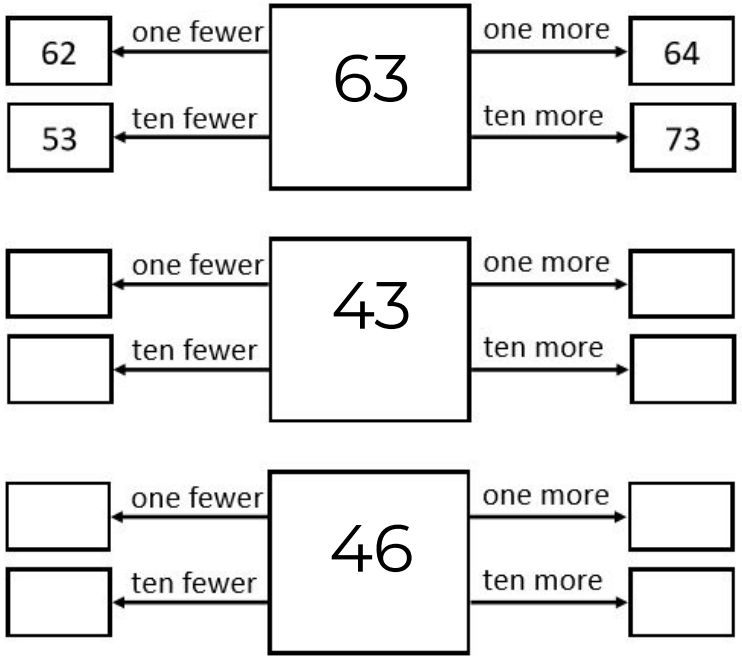

Fill in the missing numbers.

Independent Learning

2.

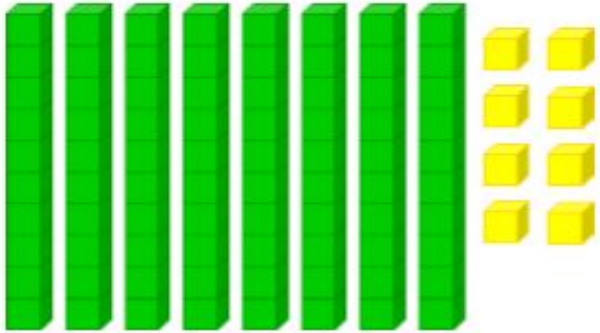

Make the numbers using Dienes then complete the sentences.

98 is _____ 88.

78 is _____ 88.

89 is _____ 88.

87 is _____ 88.

one more than

ten more than

one fewer than than

ten fewer

Independent Learning

Which number is one more?
Which number is one fewer?
Which number is ten more?
Which number is ten fewer?

1.

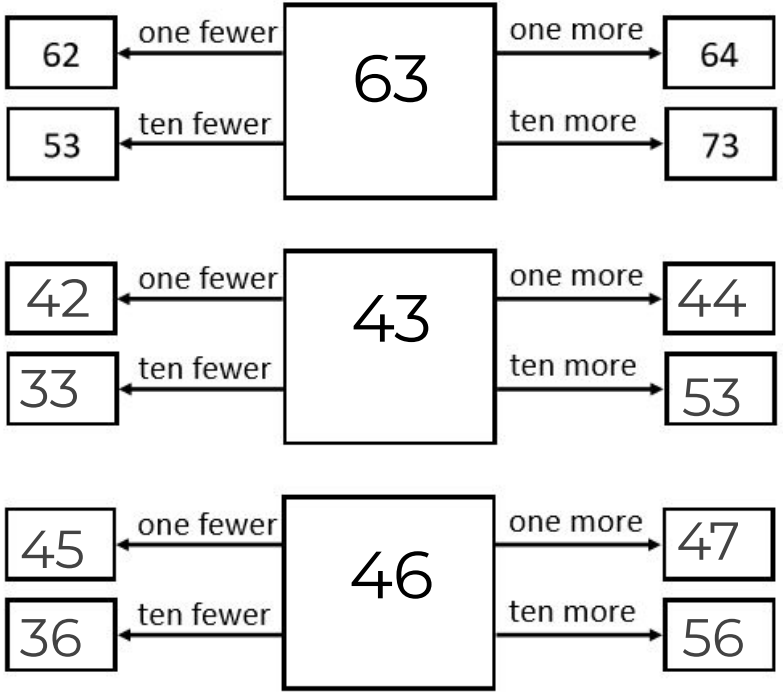

Fill in the missing numbers.

Independent Learning

2.

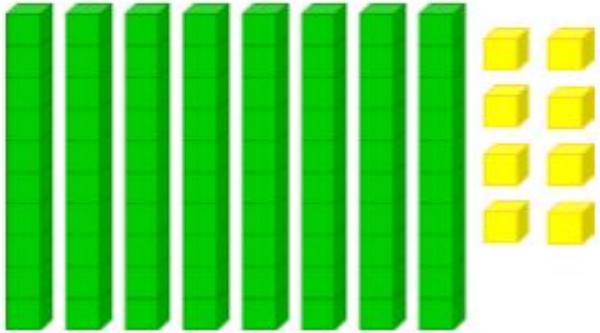

Make the numbers using Dienes then complete the sentences.

98 is ten more than 88.

78 is ten fewer than 88.

89 is one more than 88.

87 is one fewer than 88.

one more than

ten more than

one fewer than than

ten fewer